ixamBee Prepare 50% Faster

- Question No. 1

Five friends, P, Q, R, S and T are sitting in a row facing south. Q is sitting in the centre position. P is sitting at the west end. T and R are sitting on one side of Q. Two persons are sitting between P and R. Who is sitting between Q and P?

Options :

1. Q
2. T
3. S
4. R
5.

Answer : S

- Question No. 2

Select the option that is related to the third term in the same way as the second term is related to the first term.

Bhubaneswar : Odisha :: Aizawl : ?

Options :

1. Mizoram
2. Meghalaya
3. Manipur
4. Tripura
5.

Answer : Mizoram

- Question No. 3

Select the number from among the given options that can replace the question mark (?) in the following series.

19, 23, 32, 48, 73, ?

Options :

1. 109
2. 108
3. 111
4. 103
5.

Answer : 109

- Question No. 4

Study the given pattern carefully and select the number that can replace the question mark (?) in it.

13 26 39

30 42 ?

17 16 15

Options :

1. 40
2. 45
3. 54
4. 60
5.

Answer : 54

- Question No. 5

In a certain code language, 'ARROW' is written as 'FOOSE' and 'GERM' is written as 'THOR'. How will 'MOWER' be written in that language?

Options :

ixamBee Prepare 50% Faster

1. SHORE
2. ROSHE
3. RSEHO
4. HORSE
5.

Answer : RSEHO

- Question No. 6

Select the combination of letters that when sequentially placed in the blanks of the given series will complete the series.

C 2 _ X 2 C C _ X X 2 _ C 2 _ X _ C

Options :

1. C2X2X
2. X2CX2
3. AXX2C
4. XCX2C
5.

Answer : X2CX2

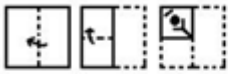

- Question No. 7

ixamBee
Prepare 50% Faster

The sequence of folding a piece of paper and the manner in which the folded paper has been cut is shown in the following figures. How would this paper look when unfolded?

1. 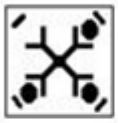

2. 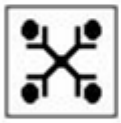

3. 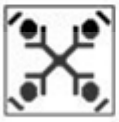

4. 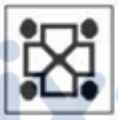

Options :

1. 1
2. 2
3. 3
4. 4
5.

Answer : 3

- Question No. 8

Select the letter-cluster from among the given options that can replace the question mark (?) in the following series.

SKH, PMG, MOF, JQE, ?

Options :

1. GSD

ixamBee Prepare 50% Faster

2. SDF
3. GTD
4. HSD
5.

Answer : GSD

- Question No. 9

Four letter-clusters have been given, out of which three are alike in some manner and one is different. Select the letter-cluster that is different.

Options :

1. HIJ
2. QRS
3. DEF
4. NMP
5.

Answer : NMP

ixamBee Prepare 50% Faster

- Question No. 10

Eight friends, A, B, C, D, E, F, G and H, are sitting in a straight line, all facing the north. F is sitting between D and G. B is sitting between H and A. E is third to the left of G. G is sitting at one of the corners. H is third to the left of C. Who is sitting between A and E?

Options :

1. B
2. H
3. D
4. C
5.

Answer : C

ixamBee
Prepare 50% Faster

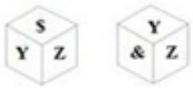

- Question No. 11

Two different positions of the same dice marked with the letters/symbols X, $, Y, &, Z and @ are shown. Select the letter/symbol that will be on the face opposite to the face having the symbol $.

1. &
2. Z
3. @
4. X

Options :

1. 1
2. 2
3. 3
4. 4
5.

ixamBee
Prepare 50% Faster

Answer : 1

- Question No. 12

In a certain code language, 'India is my country' means '8573', 'Sam is my friend' means '8634', 'My country' means '73' and 'Team India' means '59'. What number is the code for 'Country'?

Options :

1. 5
2. 7
3. 8
4. 3

ixamBee Prepare 50% Faster

5.

Answer : 7

- Question No. 13

'R+S' means 'R is the daughter of S'. 'R−S' means 'R is the husband of S'.'R × S' means 'R is the brother of S'. If 'T × V + Z', then which of the following options is true?

Options :

1. T is the uncle of Z.
2. T is the father of Z.
3. T is the son of Z.
4. T is the brother of Z.
5.

Answer : T is the son of Z.

- Question No. 14

Select the correct option that indicates the arrangement of the given words in the order in which they appear in an English dictionary.

1. Prestige

2. Pristine

3. Prescribe

4. Prepaid

5. Premium

Options :

1. 4, 5, 3, 2, 1
2. 5, 3, 4, 1, 2

ixamBee Prepare 50% Faster

3. 5, 4, 3, 1, 2
4. 4, 5, 3, 1, 2
5.

Answer : 5, 4, 3, 1, 2

- Question No. 15

Select the option that is related to the third term in the same way as the second term is related to the first term.

BLOCK : LBPKC :: MARGIN : ?

Options :

1. OHQHBL
2. OHBHQL
3. OBHQHL
4. OHHQBL
5.

Answer : OHHQBL

ixamBee Prepare 50% Faster

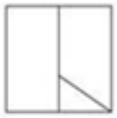

- Question No. 16

Select the option in which the given figure is embedded (rotation is NOT allowed).

1. 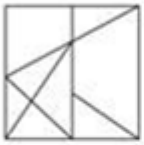

2. 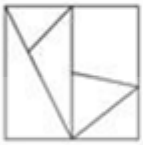

3. 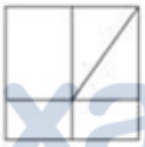

4. 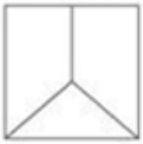

Options :

1. 1
2. 2
3. 3
4. 4
5.

Answer : 1

- Question No. 17

Select the number from among the given options that can replace the question mark (?) in the following series.

24, 40, 64, 104, ?, 312

Options :

1. 228
2. 176
3. 154
4. 168
5.

Answer : 176

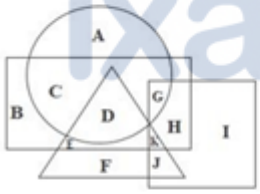

- Question No. 18

In the following Venn diagram, the circle represents 'vegetables', the triangle represents 'roots', the square represents 'hard soil', and the rectangle represents 'summer'. Which of the following letters represents root vegetables that grow in summer but NOT in hard soil?

1. D
2. K
3. E
4. G

Options :

1. 1
2. 2
3. 3
4. 4
5.

Answer : 1

ixamBee Prepare 50% Faster

- Question No. 19

Select the option that is related to the third number in the same way as the second number is related to the first number.

31 : 90 :: 43 : ?

Options :

1. 130
2. 125
3. 102
4. 75
5.

Answer : 102

- Question No. 20

Read the given statements and conclusions carefully. Assuming that the information given in the statements is true, even if it appears to be at variance with commonly known facts, decide which of the given conclusions logically follow(s) from the statements.

Statements:

All blues are whites.

Some whites are greys.

Conclusions:

I. All greys are whites.

II. All greys are blues.

Options :

1. Neither conclusion I nor conclusion II follows

ixamBee Prepare 50% Faster

2. Only conclusion I follows
3. Only conclusion II follows
4. Both the conclusions follow
5.

Answer : Neither conclusion I nor conclusion II follows

- Question No. 21

When a number is added to its multiple of 5 and its square, the sum of these three numbers is 91. Find the number.

Options :

1. 9
2. 11
3. 7
4. 6
5.

Answer : 7

- Question No. 22

In a certain code language, 'CIRCLE' is written as 'DLWAHY'. How will 'SQUARE' be written in that language?

Options :

1. TTPNKY
2. TNZYVY
3. TTZYNY
4. TNPYVY
5.

Answer : TTZYNY

- Question No. 23

In an imaginary mathematical system, symbol '–' stands for addition, symbol '+' stands for division, symbol '×' stands for subtraction, and symbol '÷' stands for multiplication. All other rules of mathematics are the same as in the existing system. What is the value of the following expression?

240 × 72 + 8 ÷ 24 – 6

Options :

1. 30
2. 36
3. 26
4. 19
5.

Answer : 30

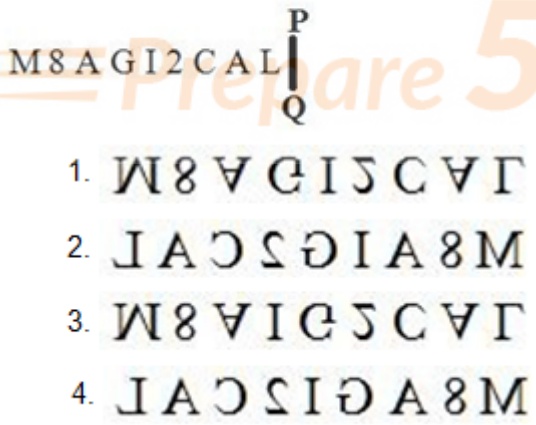

- Question No. 24

Select the correct mirror image of the given combination when the mirror is placed at 'PQ' as shown.

Options :

1. 1
2. 2
3. 3
4. 4

5.

Answer : 4

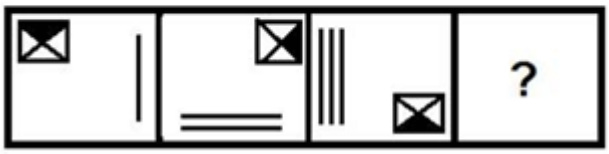

- Question No. 25

Select the figure from among the given options that can replace the question mark (?) in the following series.

1. 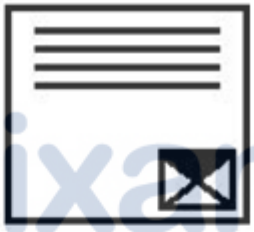

2. 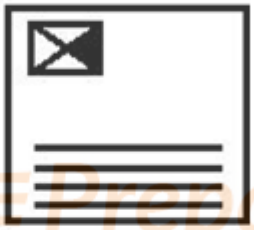

3. 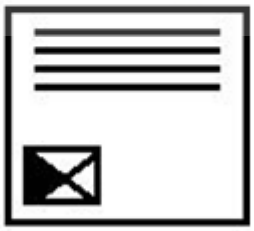

4. 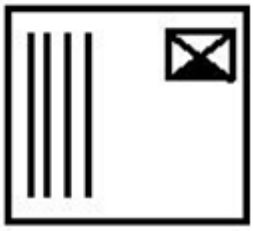

Options :

ixamBee Prepare 50% Faster

1. 1
2. 2
3. 3
4. 4
5.

Answer : 3

- Question No. 26

Which of the following Articles of the Constitution of India is related to the promotion of co-operative societies?

Options :

1. 43A
2. 43B
3. 31A
4. 31B
5.

Answer : 43B

ixamBee Prepare 50% Faster

- Question No. 27

Which of the following nations was India's top trading partner in the financial year 2019-20?

Options :

1. China
2. The US
3. Mauritius
4. Japan
5.

Answer : The US

ixamBee Prepare 50% Faster

- Question No. 28

After the death of Guru Gobind Singh in 1708, the Khalsa revolted against the Mughal authority under the leadership of _____.

Options :

1. Guru Angad
2. Guru Amar Das
3. Banda Bahadur
4. Guru Nanak Dev
5.

Answer : Banda Bahadur

- Question No. 29

Who among the following founded the newspaper 'Sambad Kaumudi'?

Options :

1. Rash Bihari Bose
2. Raja Ram Mohan Roy
3. Shishir Kumar Ghosh
4. Ishwar Chandra Vidyasagar
5.

Answer : Raja Ram Mohan Roy

- Question No. 30

Which of the following set of countries participated in the Malabar Naval Exercise 2020?

Options :

1. India, Japan and the US
2. India, Israel and the US

ixamBee Prepare 50% Faster

3. India, Australia, Israel and the US
4. India, Australia, Japan and the US
5.

Answer : India, Australia, Japan and the US

- Question No. 31

Sarayu river is a tributary of which river?

Options :

1. Pindar
2. Bhagirathi
3. Tons
4. Sharda
5.

Answer : Sharda

- Question No. 32

On 26 January 2019, the Constitution of India completed 69 years of its existence. In these years, it was amended _____ times (as on 12 January 2019).

Options :

1. 100
2. 103
3. 109
4. 106
5.

Answer : 103

- Question No. 33

ixamBee Prepare 50% Faster

Which year marks the beginning of phase 2 of the Swachh Bharat Mission (Grameen)?

Options :

1. 2020-21
2. 2019-20
3. 2018-19
4. 2021-22
5.

Answer : 2020-21

- Question No. 34

Who among the following represents India in archery?

Options :

1. Deepika Kumari
2. Soumyajit Ghosh
3. Neeraj Chopra
4. Manika Batra
5.

Answer : Deepika Kumari

- Question No. 35

_____ represents the high point of an eclectic art, which, in the 7th and 8th centuries under the Chalukya dynasty, achieved a harmonious blend of architectural forms from northern and southern India.

Options :

1. Kochi
2. Pattadakal
3. Konark
4. Bhimbetka

ixamBee Prepare 50% Faster

5.

Answer : Pattadakal

- Question No. 36

_____ is known as viticulture.

Options :

1. growing vegetables, flowers and fruits
2. cultivation of grapes
3. breeding of fish
4. rearing of silkworms
5.

Answer : cultivation of grapes

- Question No. 37

Who among the following is best known for his plays 'Yayati' and 'Tughlaq'?

Options :

1. Viju Khote
2. Shreeram Lagoo
3. Girish Karnad
4. Mohammed Zahur Khayyam
5.

Answer : Girish Karnad

- Question No. 38

Faqir Chand Kohli, who passed away in November 2020, was known as the '_____'.

Options :

ixamBee Prepare 50% Faster

1. Father of Indian Civil Services
2. Father of Indian Space Programme
3. Father of Indian Prehistory
4. Father of Indian Software (IT) Industry
5.

Answer : Father of Indian Software (IT) Industry

- Question No. 39

In a molecule of water, the ratio of the mass of hydrogen to that of oxygen is:

Options :

1. 1 : 8
2. 1 : 4
3. 1 : 2
4. 1 : 16
5.

Answer : 1 : 8

ixamBee Prepare 50% Faster

- Question No. 40

Union Minister of Education launched a free mobile app called _____ , on 5 September 2020.

Options :

1. EnglishPro
2. Beelinguapp
3. Duolingo
4. Hello Talk
5.

Answer : EnglishPro

ixamBee Prepare 50% Faster

- Question No. 41

  particles are doubly charged ions of _____.

  Options :

  1. Lithium
  2. Beryllium
  3. Helium
  4. Hydrogen
  5.

  Answer : Helium

- Question No. 42

  Which of the following institutions started the 'Team Halo' initiative in November 2020?

  Options :

  1. World Bank
  2. United Nations
  3. World Health Organization
  4. World Trade Organization
  5.

  Answer : United Nations

- Question No. 43

  With which of the following sports would you associate the team 'Kerala Blasters'?

  Options :

  1. Football
  2. Badminton
  3. Kabaddi

ixamBee Prepare 50% Faster

4. Cricket
5.

Answer : Football

- Question No. 44

Which of the following is the traditional bamboo dance of the Mizos?

Options :

1. Moyashai
2. Udoho
3. Cheraw
4. Aaluyattu
5.

Answer : Cheraw

- Question No. 45

The Third Battle of Panipat between the Marathas and Ahmad Shah Durrani , the ruler of Afghanistan was fought in the year:

Options :

1. 1781
2. 1851
3. 1761
4. 1831
5.

Answer : 1761

- Question No. 46

ixamBee Prepare 50% Faster

In November 2020, the Board of Control for Cricket in India (BCCI) announced _____ as Team India's kit sponsor till 2023.

Options :

1. Byju's
2. N ke
3. MPL Sports
4. Oppo
5.

Answer : MPL Sports

- Question No. 47

Raja Todar Mal was the Revenue Minister during the reign of which of the following Mughal emperors?

Options :

1. Humayun
2. Shah Jahan
3. Jahangir
4. Akbar
5.

Answer : Akbar

- Question No. 48

As per calculations done in 2011-2012, the poverty line for a person of rural India got fixed at ____ per month.

Options :

1. ₹816
2. ₹752
3. ₹1,000
4. ₹687

5.

Answer : ₹816

- Question No. 49

Five rivers from Punjab (India) enter the river _____ at Mithankot in Pakistan.

Options :

1. Indus
2. Yamuna
3. Ganga
4. Brahmaputra
5.

Answer : Indus

- Question No. 50

_____ is a simple device that is used to either break the electric circuit, or to complete it.

Options :

1. Transistor
2. Switch
3. Capacitor
4. Resistor
5.

Answer : Switch

- Question No. 51

The perimeter of an equilateral triangle is $36\sqrt{3}$ cm. Find its height.

Options :

1. 18 cm
2. 9 cm
3. 10 cm
4. 6 cm
5.

Answer : 18 cm

- Question No. 52

A person crosses a 1600 m long street in 4 min. What is his speed (in km/h)?

Options :

1. 22
2. 14
3. 20
4. 24
5.

Answer : 24

- Question No. 53

A chair is sold for Rs 720 after giving a discount of 10% on its marked price. The cost price of the chair is Rs 640. If it is sold at the marked price, then the profit percentage will be:

Options :

1. 30%
2. 20%
3. 18%
4. 25%
5.

Answer : 25%

ixamBee Prepare 50% Faster

- Question No. 54

What is 12% of 4% of 7% of 2 x 10^6 ?

Options :

1. 386
2. 583
3. 672
4. 121
5.

Answer : 672

- Question No. 55

A solid metallic rectangular block of dimensions 112 cm × 44 cm × 25 cm is melted and recast into a cylinder of radius 35 cm. The curved surface area (in cm^2) of the cylinder is: (Take π = 22/7)

Options :

1. 7260
2. 6600
3. 7040
4. 6160
5.

Answer : 7040

- Question No. 56

Find the value of 45 - 3 x (4 of 6 + 12 ÷ 3 × 6 – 4 × 5) + 6.

Options :

1. -45
2. -135

ixamBee Prepare 50% Faster

3. -33
4. -30
5.

Answer : -33

- Question No. 57

By selling 36 m of jute, a shopkeeper gains an amount equal to the selling price of 12 m of jute. Find the gain percentage.

Options :

1. 50%
2. 40%
3. 45%
4. 55%
5.

Answer : 50%

- Question No. 58

Divide Rs 2,760 in to two parts such that when these are invested for 2 and 4 years, respectively, at the rate of 5% per annum simple interest, the amounts received are equal. What is the second part (in Rs) invested?

Options :

1. 1,100
2. 1,500
3. 1,320
4. 1,440
5.

Answer : 1,320

ixamBee Prepare 50% Faster

- Question No. 59

A 725 m long train passes a tunnel 235 m long in 48 seconds. Find the speed of the train.

Options :

1. 42 km/h
2. 72 km/h
3. 36 km/h
4. 100 km/h
5.

Answer : 72 km/h

- Question No. 60

A batsman scored 124 runs, which included 6 boundaries and 10 sixes. What percentage of his total score did he make by running between the wickets?

Options :

1. 28(19/31) %
2. 24(1/31) %
3. 32(8/31)%
4. 35(3/31)%
5.

Answer : 32(8/31)%

- Question No. 61

The salaries of Ravi and Sumit are in the ratio 4: 5. If the salary of each is increased by Rs6,000 the new ratio becomes 35:40. What will be Sumit's increased salary?

Options :

1. 26,000

ixamBee Prepare 50% Faster

2. 36,000
3. 16,000
4. 1,60,000
5.

Answer : 16,000

- Question No. 62

Anu is four times as good as Binni in completing a task. Together they finish the same task in 7 hours. In how many hours will Anu alone complete the task?

Options :

1. 22
2. 35/4
3. 31/4
4. 24
5.

Answer : 35/4

ixamBee Prepare 50% Faster

- Question No. 63

The number of students in class IX and class X is 42 and 45, respectively. The ratio of the number of boys to girls in classes is IX and X is 9: 5 and 8: 7, respectively. What is the difference between the total number of boys and the total number of girls in both the classes taken together?

Options :

1. 11
2. 12
3. 17
4. 15
5.

Answer : 15

ixamBee Prepare 50% Faster

- Question No. 64

P, Q and R can complete a work in 10 days. 20 days and 30 days, respectively, working alone. How soon can the work be completed if P is assisted by Q and R on alternate days?

Options :

1. 7 days
2. 9 days
3. 5 days
4. 6(1/2) days
5.

Answer : 7 days

- Question No. 65

A loss of 10(1/2)% gets converted into a profit of 11(3/5)% when the selling price is increased by Rs132.60. The cost price (in Rs) of the article is:

Options :

1. 750
2. 800
3. 600
4. 500
5.

Answer : 600

- Question No. 66

The greatest number that will divide 398, 437 and 5425 leaving 7, 12 and 2 as remainders, respectively, is:

Options :

1. 11

ixamBee Prepare 50% Faster

2. 15
3. 17
4. 19
5.

Answer : 17

- Question No. 67

If the average of two numbers is 13 and the square root of their product is 12, then the difference between the numbers is:

Options :

1. 10
2. 18
3. 8
4. 12
5.

Answer : 10

ixamBee Prepare 50% Faster

- Question No. 68

The average of 10 observations is 46. It was realized later that an observation was misread as 42 in place of 142. The correct average is:

Options :

1. 52
2. 46
3. 58
4. 56
5.

Answer : 56

ixamBee Prepare 50% Faster

- Question No. 69

The ratio of A's and B's salary is 6 : 7. If B's salary is increased by 5(1/2)%, then his total salary becomes Rs 1,26,600. The salary (in Rs) of A is:

Options :

1. 1,10,000
2. 1,20,000
3. 1,40,000
4. 1,35,000
5.

Answer : 1,20,000

- Question No. 70

The certain sum amounts to Rs 9,982.50 in 2(1/2) years at 12% p.a., interest compounded 10-monthly. The sum (in Rs) is:

Options :

1. 8,500
2. 7,800
3. 8,000
4. 7,500
5.

Answer : 7,500

- Question No. 71

If a nine-digit number 389x6378y is divisible by 72, then the value of √(6x + 7y) will be

Options :

1. 8

ixamBee Prepare 50% Faster

2. 5
3. 6
4. 4
5.

Answer : 8

- Question No. 72

The value of 3 × 7 + 5 – 6 ÷ 3 – 9 + 45 ÷ 5 × 4 – 45 is:

Options :

1. 9
2. 6
3. 7
4. 36
5.

Answer : 6

- Question No. 73

A TV was available for Rs 14,500. The price came down to Rs 11,890 during the Diwali sale. What is the percentage discount?

Options :

1. 19.56%
2. 19%
3. 18%
4. 17.6%
5.

Answer : 18%

ixamBee Prepare 50% Faster

- Question No. 74

A shopkeeper sold an article at a gain of 20%. Had he bought it for 20% less than the original cost and sold it for ₹10 less, he would have gained 25%. Then the Cost Price of the article is:

Options :

1. ₹50
2. ₹40
3. ₹60
4. ₹45
5.

Answer : ₹50

- Question No. 75

A certain sum amounts to ₹13200 after 4 years and to ₹16400 after 8 years at the same rate per cent p.a. at simple interest. The simple interest (in ₹) on the same sum at 10% p.a. for 3(1/5) years will be:

Options :

1. 4000
2. 3200
3. 2500
4. 3500
5.

Answer : 3200

- Question No. 76

Select the most appropriate synonym of the given word.

Visible

Options :

ixamBee Prepare 50% Faster

1. Secret
2. Apparent
3. Vague
4. Hidden
5.

Answer : Apparent

- Question No. 77

Select the most appropriate option that can substitute the bold word in the given sentence

Microwave ovens heat food quickly, **anxiously** and safely, but do not brown or bake food in the way that conventional ovens do.

Options :

1. Angrily
2. Efficiently
3. Beautifully
4. Accidently
5.

ixamBee Prepare 50% Faster

Answer : Efficiently

- Question No. 78

Select the most appropriate option to fill in the blank.

A _____ mind rarely meets a dead end; it continues the search for the answers.

Options :

1. Peculiar
2. Weird
3. Curious
4. Strange

ixamBee Prepare 50% Faster

5.

Answer : Curious

- Question No. 79

The following sentence has been divided into parts. One of them may contain an error. Select the part that contains the error from the given options. If you don't find any error, mark 'No error' as your answer.

She left / hers umbrella / at the office.

Options :

1. No error
2. hers umbrella
3. She left
4. at the office
5.

Answer : hers umbrella

- Question No. 80

Select the option that can be used as a one-word substitute for the given group of words.

A person who knows everything

Options :

1. Naïve
2. Omniscient
3. Intelligent
4. Omnipresent
5.

Answer : Omniscient

ixamBee Prepare 50% Faster

- Question No. 81

The following sentence has been split into four segments. Identify the segment that contains a grammatical error

Mohan told to / Sagar that he / was looking / very pale.

Options :

1. very pale
2. Sagar that he
3. Mohan told to
4. was looking
5.

Answer : Mohan told to

- Question No. 82

Select the most appropriate option that can substitute the bold segment in the given sentence. If there is no need to substitute it, select 'No substitution required'.

I'm sure he will grab the chance **to earn** some extra money.

Options :

1. No substitution required
2. of earns
3. to earned
4. to earns
5.

Answer : No substitution required

- Question No. 83

Select the option that can be used as a one-word substitute for the given group of words.

One who examines a company's financial records

Options :

1. Conductor
2. Author
3. Auditor
4. Instructor
5.

Answer : Auditor

- Question No. 84

Select the most appropriate option to fill in the blank.

The doctor _____ her to stop eating fried food.

Options :

1. Advised
2. Considered
3. Arranged
4. Expressed
5.

Answer : Advised

- Question No. 85

Select the most appropriate option that can substitute the bold segment in the given sentence. If there is no need to substitute it, select 'No substitution required'.

You need to get the cholesterol **from out of your system.**

Options :

1. Out of your system

ixamBee Prepare 50% Faster

2. No substitution required
3. Out your system
4. From out of your system
5.

Answer : Out of your system

- Question No. 86

Select the most appropriate option to fill in the blank.

A dialogue is a _____ between two or more people.

Options :

1. Conversation
2. Commission
3. Convertible
4. Conversion
5.

Answer : Conversation

ixamBee Prepare 50% Faster

- Question No. 87

Select the most appropriate meaning of the given idiom.

Play for time

Options :

1. To do something in the stipulated time
2. To make excuses or do things to gain time
3. To play something for the sake of old times
4. To play music in the time provided
5.

Answer : To make excuses or do things to gain time

ixamBee Prepare 50% Faster

- Question No. 88

Select the INCORRECTLY spelt word.

Options :

1. Aniversary
2. Felicitate
3. Congratulations
4. Response
5.

Answer : Aniversary

- Question No. 89

Select the most appropriate meaning of the given idiom.

To breathe one's last

Options :

1. To take a major decision
2. To give final verdict
3. To make a plot
4. To die
5.

Answer : To die

- Question No. 90

Select the INCORRECTLY spelt word.

Options :

1. Delivery

ixamBee Prepare 50% Faster

2. Stationary
3. Dictionery
4. Voluntary
5.

Answer : Dictionery

- Question No. 91

The following sentence has been split into four segments. Identify the segment that contains a grammatical error.

Neither the manager / nor the employees was / aware of the / shortage of raw materials.

Options :

1. Neither the manager
2. shortage of raw materials
3. nor the employees was
4. aware of the
5.

Answer : nor the employees was

ixamBee Prepare 50% Faster

- Question No. 92

Select the option that can be used as a one-word substitute for the given group of words.

Anything that leads to death

Options :

1. Scary
2. Serious
3. Fatal
4. Ominous
5.

Answer : Fatal

ixamBee Prepare 50% Faster

- Question No. 93

Select the most appropriate ANTONYM of the given word.

Vital

Options :

1. Critical
2. Trivial
3. Manual
4. Crucial
5.

Answer : Trivial

- Question No. 94

Select the most appropriate ANTONYM of the given word.

Precarious

Options :

1. Safe
2. Dangerous
3. Uncertain
4. Perilous
5.

Answer : Safe

- Question No. 95

Select the most appropriate SYNONYM of the given word.

Threat

ixamBee Prepare 50% Faster

Options :

1. Suggestion
2. Proof
3. Attention
4. Risk
5.

Answer : Risk

Direction:

In the following passage, some words have been deleted. Read the passage carefully and select the most appropriate option to fill in each blank.

When the air is clear, the sunset (1)_____ yellow, because the light from the sun has passed a long distance through air and the blue light (2)_____ scattered away. If the air is polluted with small particles, natural (3)_____ otherwise, the sunset will be more red. Sunsets over the sea may also be orange, (4)_____ salt particles in the air. The sky (5)_____ the sun is seen reddened, as well as the light coming directly from the sun.

- Question No. 96

Select the most appropriate option to fill in blank no. 1.

Options :

1. Is
2. Appears
3. has appeared
4. appeared
5.

Answer : Appears

Direction:

In the following passage, some words have been deleted. Read the passage carefully and select the most appropriate option to fill in each blank.

ixamBee Prepare 50% Faster

When the air is clear, the sunset (1)_____ yellow, because the light from the sun has passed a long distance through air and the blue light (2)_____ scattered away. If the air is polluted with small particles, natural (3)_____ otherwise, the sunset will be more red. Sunsets over the sea may also be orange, (4)_____ salt particles in the air. The sky (5)_____ the sun is seen reddened, as well as the light coming directly from the sun.

- Question No. 97

Select the most appropriate option to fill in blank no. 2.

Options :

1. Has
2. Was
3. will be
4. has been
5.

Answer : has been

Direction:

In the following passage, some words have been deleted. Read the passage carefully and select the most appropriate option to fill in each blank.

When the air is clear, the sunset (1)_____ yellow, because the light from the sun has passed a long distance through air and the blue light (2)_____ scattered away. If the air is polluted with small particles, natural (3)_____ otherwise, the sunset will be more red. Sunsets over the sea may also be orange, (4)_____ salt particles in the air. The sky (5)_____ the sun is seen reddened, as well as the light coming directly from the sun.

- Question No. 98

Select the most appropriate option to fill in blank no. 3.

Options :

1. If
2. But

ixamBee Prepare 50% Faster

3. Or
4. And
5.

Answer : Or

Direction:

In the following passage, some words have been deleted. Read the passage carefully and select the most appropriate option to fill in each blank.

When the air is clear, the sunset (1)_____ yellow, because the light from the sun has passed a long distance through air and the blue light (2)_____ scattered away. If the air is polluted with small particles, natural (3)_____ otherwise, the sunset will be more red. Sunsets over the sea may also be orange, (4)_____ salt particles in the air. The sky (5)_____ the sun is seen reddened, as well as the light coming directly from the sun.

- Question No. 99

Select the most appropriate option to fill in blank no. 4.

Options :

1. For
2. due to
3. because
4. as
5.

Answer : due to

Direction:

In the following passage, some words have been deleted. Read the passage carefully and select the most appropriate option to fill in each blank.

When the air is clear, the sunset (1)_____ yellow, because the light from the sun has passed a long distance through air and the blue light (2)_____ scattered away. If the air is polluted with small particles, natural (3)_____ otherwise, the sunset will be more red. Sunsets over the sea may also be orange, (4)_____ salt particles in the air. The sky (5)_____ the sun is seen reddened, as well as the light coming directly from the sun.

- Question No. 100

Select the most appropriate option to fill in blank no. 5.

Options :

1. Across
2. Through
3. Along
4. Around
5.

Answer : Around

Attempt Mock Test Now

All ixamBee Mock Test are FREE @ www.ixamBee.com