ixamBee Prepare 50% Faster

- Question No. 1

Arrange the given words in the sequence in which they occur in the dictionary.

1. Dear

2. Dean

3. Deal

4. Dead

5. Death

Options :

1. 43251
2. 43215
3. 13245
4. 13254
5.

Answer : 43215

- Question No. 2

Eight boys B1, B2, B3, B4, B5, B6, B7 and B8 are sitting in a row facing towards the north (not necessarily in the same order). B6 is fifth to the right of B1. B4 is fifth to the right of B5, B5 is to the immediate right of B1. B8 is third to the left of B4. B2 is third to the right of B7. B7 is an immediate neighbour of B1.

Who is sitting on the immediate left of B1?

Options :

1. B6
2. B7
3. B2

4. B8
5.

Answer : B7

- Question No. 3

Select the option that is related to the third word in the same way as the second word is related to the first word.

Bicycle : Pedal :: Car:?

Options :

1. Shovel
2. Door
3. Hammer
4. Wheel
5.

Answer : Wheel

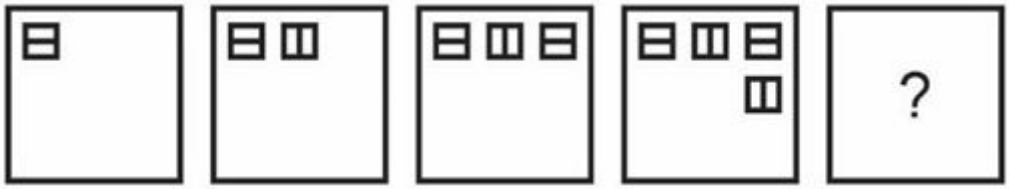

- Question No. 4

In the following question, select the figure which can be placed at the sign of question mark (?) from the given alternatives.

ixamBee Prepare 50% Faster

1. 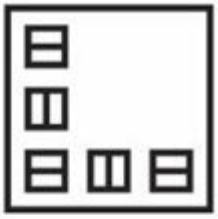

2. 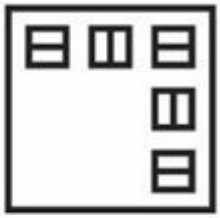

3. 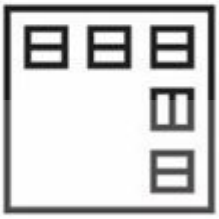

4. 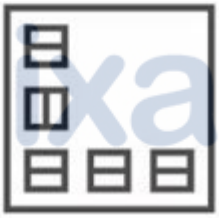

Options :

1. 1
2. 2
3. 3
4. 4
5.

Answer : 2

- Question No. 5

Five friends Alex, Ben, Chris, David, and Emma are sitting around a circular table facing the center. Alex sits to the immediate right of Ben. Alex is not sitting next to Chris or David. David is to the immediate right of Emma. Who is sitting to the immediate right of Chris?

Options :

1. Emma
2. Ben
3. Alex
4. David
5.

Answer : Ben

- Question No. 6

Which two signs should be interchanged to make the given equation correct?

28 +12 – 21 ÷ 7 × 4 = 60

Options :

1. × and –
2. + and +
3. × and +
4. × and +
5.

Answer : × and –

Direction:
Three Statements are given followed by two conclusions numbered I and II. Assuming the statements to be true, even if they seem to be at variance with commonly known facts, decide which of the conclusions logically follow(s) from the statements.

- Question No. 7

Statement I: All bats are balls.

Statement II: All balls are badmintons.

Statement III: All badmintons are wickets.

Conclusion I: All bats are wickets.

Conclusion II: Some badmintons are bats.

Options :

1. Neither conclusion I nor II follows
2. Both conclusions I and II follow
3. Only conclusion II follows
4. Only conclusion I follows
5.

Answer : Both conclusions I and II follow

- Question No. 8

In the following question, select the missing number from the given series.

142, 150, 123, 187, 62, ?

Options :

1. 300
2. 285
3. 281
4. 278
5.

Answer : 278

- Question No. 9

In the following question, select the related letter pair from the given alternatives.

KW : FR :: ?

Options :

1. OC : CP
2. AB : BM
3. BM : WO
4. IU : DP
5.

Answer : IU : DP

- Question No. 10

'I × J' means 'I is the mother of J'

'I + J' means 'I is the husband of J'

'I ÷ J' means 'I is the sister of J'

I – J means 'I is the brother of J'

How is Q related to Z in the expression 'Q ÷ X + Y × Z'?

Options :

1. Father's sister
2. Wife's sister
3. Daughter
4. Wife
5.

Answer : Father's sister

- Question No. 11

Which of the following letter-number cluster will replace the question mark (?) in the given series?

TJM10, ULP12, VNS14, WPV16, XRY18, ?

Options :

1. YTB21
2. YSZ21
3. YTB20
4. YSZ20
5.

Answer : YTB20

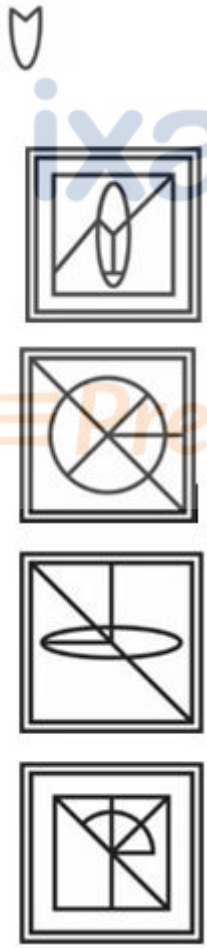

- Question No. 12

From the given option figures, select the one in which the question figure is hidden/embedded. (rotation is not allowed)

Options :

1. 1

ixamBee Prepare 50% Faster

2. 2
3. 3
4. 4
5.

Answer : 1

- Question No. 13

In a certain code language, 'LAMP' is coded as 'IWJL'. What is the code for 'LOGS' in that code language?

Options :

1. IKDP
2. IJDO
3. IKEO
4. IKDO
5.

Answer : IKDO

ixamBee Prepare 50% Faster

- Question No. 14

In a certain code language, 'FORCE' is coded as '83052', 'GAMES' is coded as '42761', 'FORUM' is coded as '08957'. What is the code for 'C' in that code language?

Options :

1. 5
2. 2
3. 8
4. 3
5.

Answer : 3

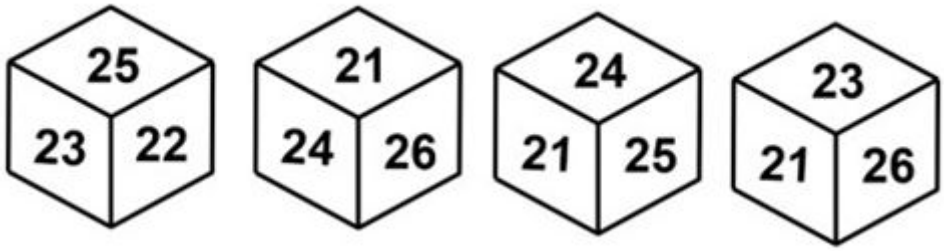

- Question No. 15

Four different positions of the same dice are given below. Find the number opposite of 23.

Options :

1. 21
2. 25
3. 26
4. 24
5.

Answer : 24

- Question No. 16

Which of the following groups of letters when sequentially placed from left to right will complete the given series?

jklmnojklmnoj_lmnojk_m_ojklmn_

Options :

1. jklm
2. kino
3. knlo
4. mnol
5.

Answer : kino

ixamBee Prepare 50% Faster

- Question No. 17

Which of the following numbers will replace the question mark (?) in the given series?

8, 18, 38, 78, 158, ?

Options :

1. 318
2. 340
3. 290
4. 268
5.

Answer : 318

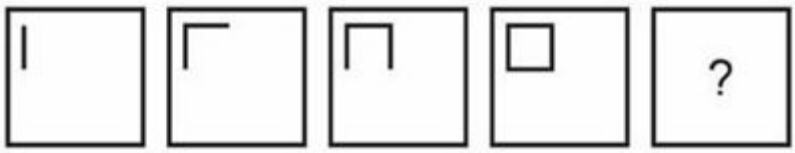

- Question No. 18

In the following question, select the figure which can be placed at the sign of question mark (?) from the given alternatives.

ixamBee Prepare 50% Faster

1. 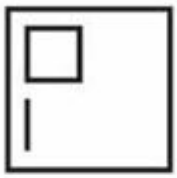

2. 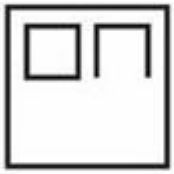

3. 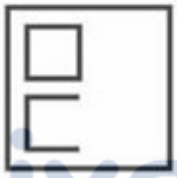

4. 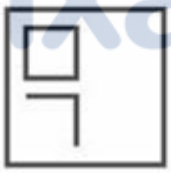

Options :

1. 1
2. 2
3. 3
4. 4
5.

Answer : 1

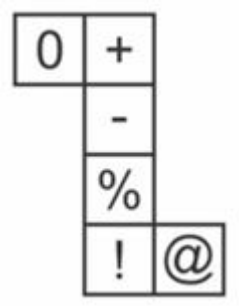

- Question No. 19

Select the cube which cannot be formed on folding the given sheet.

1. 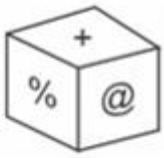

2. 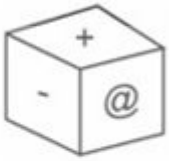

3. 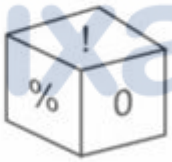

4. 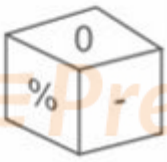

Options :

1. 1
2. 2
3. 3
4. 4
5.

Answer : 1

- Question No. 20

Which two numbers should be interchanged to make the given equation correct?

8 × 9 ÷ 4 + 5 – 3 = 2

Options :

1. 8 and 4
2. 2 and 5
3. 3 and 9
4. 9 and 2
5.

Answer : 3 and 9

- Question No. 21

Which Indian musician is the first singer to get the highest civilian honour, the Bharat Ratna?

Options :

1. Zakir Hussain
2. A.R. Rahman
3. M.S. Subbulakshmi
4. R.D. Burman
5.

Answer : M.S. Subbulakshmi

- Question No. 22

Which Indian dancer won the Sangeet Natak Akademi Award for Odissi Dance in 2018?

Options :

1. Dr. Aruna Mohanty
2. Akham Lakshmi Devi
3. Surupa Sen

ixamBee Prepare 50% Faster

4. Elam Endira Devi
5.

Answer : Surupa Sen

- Question No. 23

According to part IVA of Indian Constitution," who is a parent or guardian, has a duty to provide opportunities for education to his child or, as the case may be, ward between the age of _____."

Options :

1. 2-6
2. 6-14
3. 6-12
4. 4-14
5.

Answer : 6-14

- Question No. 24

What is the name of the earliest form of writing known in the Indian subcontinent?

Options :

1. Pali Script
2. Indus Script
3. Brahmi Script
4. Sanskrit Script
5.

Answer : Indus Script

- Question No. 25

ixamBee Prepare 50% Faster

According to the Women's Reservation Bill, 2023, how many seats in the Lok Sabha and state legislative assemblies are reserved for women?

Options :

1. Two-thirds
2. One-third
3. One-fourth
4. Half
5.

Answer : One-third

- Question No. 26

Pandit Birju Maharaj was an Indian dancer, composer, singer, and exponent of the _____ "Kalka-Bindadin" Gharana of Kathak dance in India.

Options :

1. Lucknow
2. Hyderabad
3. Agra
4. Gwalior
5.

Answer : Lucknow

- Question No. 27

The IAAF World Championships in Athletics became a fully professional competition from _____.

Options :

1. 1997
2. 1995
3. 1993

ixamBee Prepare 50% Faster

4. 1991
5.

Answer : 1997

- Question No. 28

Which institution was established in 2015, in the place of Planning commission of India?

Options :

1. NABARD
2. NITI Aayog
3. RBI
4. SEBI
5.

Answer : NITI Aayog

- Question No. 29

Barash is similar to the hindu festival Diwali, which is celebrated by which of following tribes?

Options :

1. Varli and Kokna
2. Santhal
3. Munda
4. Gond and Bhil
5.

Answer : Varli and Kokna

- Question No. 30

Rangaswami Cup is associated with sports _____.

Options :

1. Football
2. Hockey
3. Tennis
4. Badminton
5.

Answer : Hockey

- Question No. 31

Open Network for Digital Commerce (ONDC) is an initiative by _____.

Options :

1. Ministry of Statistics and Program Implementation
2. Ministry of Information and Broadcasting
3. Department for Promotion of Industry and Internal Trade
4. NITI Aayog
5.

Answer : Department for Promotion of Industry and Internal Trade

- Question No. 32

_____ is the most commonly used measure of money supply.

Options :

1. MI
2. M2
3. M4
4. M3
5.

Answer : M3

ixamBee Prepare 50% Faster

- Question No. 33

The First Economic Census of India was conducted throughout the country, except Lakshadweep, during _____in collaboration with the States/Union Territories (UTs).

Options :

1. 1977
2. 1997
3. 1967
4. 1987
5.

Answer : 1967

- Question No. 34

Who was the founder of the Satyashodhak Samaj?

Options :

1. Ghasidas
2. Haridas Thakur
3. Jyotirao Phule
4. Ishwarchandra Vidyasagar
5.

Answer : Jyotirao Phule

- Question No. 35

Who joined the Competition Commission of India (CCI) as Chairperson on 23rd May, 2023?

Options :

1. Shanti Ekambaram
2. Ravneet Kaur

ixamBee Prepare 50% Faster

3. Leena Nair
4. Naina Lal Kidwai
5.

Answer : Ravneet Kaur

- Question No. 36

When Mendeleev started his work, how many elements were known at that time?

Options :

1. 36
2. 29
3. 63
4. 47
5.

Answer : 63

- Question No. 37

Complete the statement given below with respect to the judge's removal.

The Indian Constitution :-

Options :

1. prescribes a procedure for removal of high court judges only.
2. prescribes a very difficult procedure for removal of judges.
3. does not prescribe a procedure for removal of judges.
4. prescribes a very flexible procedure for removal of judges.
5.

Answer : prescribes a very difficult procedure for removal of judges.

- Question No. 38

ixamBee Prepare 50% Faster

Which of the following statements is correct regarding badminton?

I. At the beginning of the game of badminton and when the score is even, the server serves from the left service court.

II. Server and receiver always stand in opposite service courts but on the same side.

Options :

1. Only I
2. Both I and II
3. Only II
4. Neither I nor II
5.

Answer : Neither I nor II

- Question No. 39

Which State's Chief Minister has been awarded the Bharat Ratna Dr Ambedkar Award for fear free state, in May 2023?

Options :

1. Chief Minister of UP
2. Chief Minister of Jharkhand
3. Chief Minister of Kerala
4. Chief Minister of Bihar
5.

Answer : Chief Minister of UP

- Question No. 40

_____ is the total process of collecting, compiling, analyzing and disseminating demographic, economic and social data pertaining, at a specific time, of all persons in a country or a well-defined part of a country.

Options :

1. Population
2. National Survey
3. Population Census
4. Constitution
5.

Answer : Population Census

- Question No. 41

What is the value of [41 × {36 of 4 ÷ (96 of 2 ÷ 24)}]?

Options :

1. 656
2. 697
3. 738
4. 779
5.

Answer : 738

- Question No. 42

Rs. 7200 is divided among P, Q and R in the ratio of 1/2 : 4 : 3/2 respectively. What is the share of R?

Options :

1. Rs. 2400
2. Rs. 4800
3. Rs. 600
4. Rs. 1800
5.

Answer : Rs. 1800

ixamBee Prepare 50% Faster

- Question No. 43

Rohit buys an old bat for Rs. 2320 and spends Rs. 180 on its repairing. If he sells it for Rs. 2400, then what is the loss percentage?

Options :

1. 8 percent
2. 5 percent
3. 4 percent
4. 10 percent
5.

Answer : 4 percent

- Question No. 44

If the length of a rectangle is increased by 14.28 percent, then by how much percentage its breadth should be reduced to keep the area same?

Options :

1. 12.5 percent
2. 14.28 percent
3. 14 percent
4. 16.66 percent
5.

Answer : 12.5 percent

- Question No. 45

There are 44 mangoes, 121 bananas and 11 apples, they have to be arranged in several rows in such a way that every row contains equal number of fruits and each row contains fruit of one type. What is the minimum number of rows?

Options :

1. 16
2. 15
3. 14
4. 13
5.

Answer : 16

- Question No. 46

A sum of money placed at compound interest (compounding annually) doubles itself in 10 years. Find the time in which it will amount to 4 times itself.

Options :

1. 20 years
2. 14 years
3. 10 years
4. 15 years
5.

Answer : 20 years

- Question No. 47

A student scores 75% in a test and gets 30 marks more than another student who scored 60%. What is the maximum marks in the test?

Options :

1. 120
2. 150
3. 100
4. 200

5.

Answer : 200

- Question No. 48

Evaluate:

{(175 × 72 ÷ 24 + 5) × 20} ÷ 2

Options :

1. 5800
2. 4850
3. 4300
4. 5300
5.

Answer : 5300

- Question No. 49

After working for 8 days, Rakhi finds that only 10 percent of the work is completed. She employs Poonam who is 20 percent more efficient than Rakhi. How many more days will they together take to complete the remaining work?

Options :

1. 360/7 days
2. 360/11 days
3. 340/11 days
4. 340/7 days
5.

Answer : 360/11 days

- Question No. 50

Selling price of an article is Rs. 5175 and discount of 25 percent is offered. What is the marked price of the article?

Options :

1. Rs. 6900
2. Rs. 8500
3. Rs. 6600
4. Rs. 7000
5.

Answer : Rs. 6900

- Question No. 51

R can do a work in 90 days. What percent work of the total work can be done by R in 45 days?

Options :

1. 70 percent
2. 50 percent
3. 56 percent
4. 65 percent
5.

Answer : 50 percent

- Question No. 52

Find the value of (7 + 33) × (44 ÷ 2) × (5 × 5).

Options :

1. 25,000
2. 21,000
3. 22,000
4. 22,500
5.

Answer : 22,000

- Question No. 53

In an exam, out of total number of appeared students 93 percent students passed and 9275 students failed. What is the total number of students appeared in the exam?

Options :

1. 132550
2. 132500
3. 135550
4. 135500
5.

Answer : 132500

- Question No. 54

In one year, the average monthly expenditure of Sapna was Rs. 1100 for the first 3 months of the year, Rs. 1000 for the next 5 months and Rs. 1200 for the last 4 months. If the total annual saving was Rs. 1300, then what was sapna's average monthly income?

Options :

1. Rs. 1250
2. Rs. 1270
3. Rs. 1210
4. Rs. 1200
5.

Answer : Rs. 1200

- Question No. 55

The simple interest received on a sum for 40 years is 2/5 of the sum. What is the annual rate of interest?

Options :

1. 1. 5 percent
2. 1 percent
3. 2 percent
4. 3 percent
5.

Answer : 1 percent

- Question No. 56

Both A and B sells their watch at the rate of Rs. 5000 per watch. A earned a profit of 25 percent while B incurred a loss of 10 percent. What is the ratio of cost prices of A and B?

Options :

1. 18:25
2. 17:20
3. 16:25
4. 9:10
5.

Answer : 18:25

- Question No. 57

Two trains are running in opposite direction with the same speed. If the length of each train is 320 metres and they cross each other in 18 seconds, then what is the speed of each train?

Options :

1. 48 km/hr
2. 64 km/hr
3. 72 km/hr
4. 56 km/hr

5.

Answer : 64 km/hr

- Question No. 58

The ages of 7 men in a cricket team are 26, 25, 21, 29, 24, 28 and 22. What is their average age?

Options :

1. 24
2. 22
3. 25
4. 23
5.

Answer : 25

- Question No. 59

If M : N = 9 : 6, then what is the value of (M + N) : (M – N)?

Options :

1. 5 : 1
2. 1 : 5
3. 5 : 4
4. 5 : 2
5.

Answer : 5 : 1

- Question No. 60

Marked price of a chair is Rs. 2000. After giving two successive discounts of 20 percent and x percent, the chair is sold for Rs. 1400. What is the value of x?

Options :

1. 25 percent
2. 10 percent
3. 20 percent
4. 12.5 percent
5.

Answer : 12.5 percent

- Question No. 61

Select the sentence with no spelling errors.

Options :

1. I had to play melody while simultaneously playing harmony with him.
2. I had to play melody while simultaneously playing harmuny with him.
3. I had to play melodie while simultaneously playing harmony with him.
4. I had to play melody while simultanously playing harmony with him.
5.

Answer : I had to play melody while simultaneously playing harmony with him.

Direction:

Choose the idiom/phrase that can substitute the **bold** group of words meaningfully.

- Question No. 62

He often **changes plans** while doing his work. So, his tasks remain incomplete.

Options :

1. In seventh heaven
2. Change horses in midstream
3. Break a leg
4. Spill the beans

5.

Answer : In seventh heaven

Direction:

The sentence has been divided into three parts, identify the error segment in the sentence given below. Choose no err□□if there is no error in the sentence.

- Question No. 63

She is not as taller as her older brother, but she is equally skilled in basketball.

Options :

1. She is not as taller as her
2. equally skilled in basketball.
3. older brother, but she is
4. □□ □□□□□
5.

Answer : She is not as taller as her

- Question No. 64

Four words are given, out of which only one word is spelt correct. Choose the correct spelt word.

Options :

1. SUCCESFUL
2. RELEVENT
3. SUPRISE
4. WITHHOLD
5.

Answer : WITHHOLD

- Question No. 65

ixamBee Prepare 50% Faster

Four sentences are given, out of which three have all correct spellings. Choose the sentence with the incorrect spelt word/words.

Options :

1. I slipped the ramrod down it to make sure it was loaded, then I laid it across the turnip barrel, pointing towards pap.
2. But the hope in his wisdom was at length changed into dred, for no one beleived him when he said he knew no charms.
3. That made me pretty uneasy again, but only for a minute.
4. He said he would watch out, and if they tried to come any such game on him he knew of a place six or seven mile off to stow me in.
5.

Answer : But the hope in his wisdom was at length changed into dred, for no one beleived him when he said he knew no charms.

Direction:

Select the most appropriate option for the given blank.

- Question No. 66

My puns are usually greeted _____ loud applause by my friends.

Options :

1. against
2. to
3. for
4. with
5.

Answer : with

Direction:

Improve the **bold** part of the sentence. Choose 'No improvement' as an answer if the sentence is grammatically correct.

ixamBee Prepare 50% Faster

- Question No. 67

I meet an homeless person in New York.

Options :

1. met an homeless
2. will met a homeless
3. No improvement
4. met a homeless
5.

Answer : met a homeless

- Question No. 68

Choose the word that is opposite in meaning to the given word.

Antipathy

Options :

1. Lament
2. Hate
3. Love
4. Fecund
5.

Answer : Love

Direction:
Fill in the blank with the most appropriate option.

- Question No. 69

Her mother is a wonderful host, she prepared for us a seven _____ meal all by herself.

Options :

1. coarser
2. course
3. coarse
4. courser
5.

Answer : course

Direction:
Select the most appropriate word to fill in the blank.

- Question No. 70

Mansa is not _____ than Mamta.

Options :

1. tallest
2. tall
3. taller
4. more taller
5.

Answer : tall

- Question No. 71

From the options given below choose the synonym (similar meaning) of the word:

Enervate

Options :

1. Insecure
2. Desolation
3. Devitalize
4. Secure

5.

Answer : Devitalize

Direction:

Improve the **bold** part of the sentence. Choose "No improvement' as an answer if the sentence is grammatically correct.

- Question No. 72

My aunt **has a petted** Rhode Island Red rooster.

Options :

1. have a pet
2. had a petting
3. No improvement
4. has a pet
5.

Answer : has a pet

Direction:

In the following question, out of the given four alternatives, select the alternative which best expresses the meaning of the Idiom/Phrase.

- Question No. 73

Have a good run

Options :

1. To experience joy or success in some endeavour, but only for a limited period of time
2. To escape from a prison
3. A good amount of money
4. A long journey
5.

ixamBee Prepare 50% Faster

Answer : To experience joy or success in some endeavour, but only for a limited period of time

Direction:

Identify the segment that contains a grammatical error. If there is no error, select No error.

- Question No. 74

And thereupon he sudden remembered that he was not sleeping in his wife's room, but in his study, / and the smile vanished from his face.

Options :

1. and the smile vanished from his face.
2. And thereupon he sudden remembered
3. that he was not sleeping in his wife's room, but in his study,
4. No error
5.

Answer : And thereupon he sudden remembered

Direction:

Find the part of the given sentence that has an error in it. If there is no error, choose 'No error'.

ixamBee Prepare 50% Faster

- Question No. 75

The health agency has encourage people around the world to wash their hands regularly.

Options :

1. The health agency has encourage
2. No err□□
3. people around the world to
4. wash their hands regularly.
5.

Answer : The health agency has encourage

Direction:

ixamBee Prepare 50% Faster

Read the passage carefully and select the correct answer for the given blanks out of the four alternatives.

The causes of bipolar disorder aren't completely understood, but it often (1) _____ to be hereditary. The first manic or depressive episode of bipolar disorder usually (2) _____ in the teenage years or early adulthood. The symptoms can be subtle and confusing; many people with bipolar disorder are overlooked or misdiagnosed- resulting in unnecessary (3) _____. Since bipolar disorder tends to worsen without treatment, it's important to learn (4) _____ the symptoms look like. Recognizing the problem is the first step to feeling better and getting your life back on (5) _____.

- Question No. 76

Select the most appropriate option for blank (1)

Options :

1. appears
2. signs
3. pings
4. injects
5.

Answer : appears

ixamBee Prepare 50% Faster

Direction:
Read the passage carefully and select the correct answer for the given blanks out of the four alternatives.

The causes of bipolar disorder aren't completely understood, but it often (1) _____ to be hereditary. The first manic or depressive episode of bipolar disorder usually (2) _____ in the teenage years or early adulthood. The symptoms can be subtle and confusing; many people with bipolar disorder are overlooked or misdiagnosed- resulting in unnecessary (3) _____. Since bipolar disorder tends to worsen without treatment, it's important to learn (4) _____ the symptoms look like. Recognizing the problem is the first step to feeling better and getting your life back on (5) _____.

- Question No. 77

Select the most appropriate option for blank (2)

ixamBee Prepare 50% Faster

Options :

1. differs
2. dwindles
3. occurs
4. turns
5.

Answer : occurs

Direction:
Read the passage carefully and select the correct answer for the given blanks out of the four alternatives.

The causes of bipolar disorder aren't completely understood, but it often (1) _____ to be hereditary. The first manic or depressive episode of bipolar disorder usually (2) _____ in the teenage years or early adulthood. The symptoms can be subtle and confusing; many people with bipolar disorder are overlooked or misdiagnosed-resulting in unnecessary (3) _____. Since bipolar disorder tends to worsen without treatment, it's important to learn (4) _____ the symptoms look like. Recognizing the problem is the first step to feeling better and getting your life back on (5) _____.

- Question No. 78

Select the most appropriate option for blank (3)

Options :

1. blunder
2. caressing
3. suffering
4. chaos
5.

Answer : suffering

Direction:
Read the passage carefully and select the correct answer for the given blanks out of the four alternatives.

ixamBee Prepare 50% Faster

The causes of bipolar disorder aren't completely understood, but it often (1) _____ to be hereditary. The first manic or depressive episode of bipolar disorder usually (2) _____ in the teenage years or early adulthood. The symptoms can be subtle and confusing; many people with bipolar disorder are overlooked or misdiagnosed- resulting in unnecessary (3) _____. Since bipolar disorder tends to worsen without treatment, it's important to learn (4) _____ the symptoms look like. Recognizing the problem is the first step to feeling better and getting your life back on (5) _____.

- Question No. 79

Select the most appropriate option for blank (4)

Options :

1. where
2. what
3. which
4. why
5.

Answer : what

Direction:
Read the passage carefully and select the correct answer for the given blanks out of the four alternatives.

The causes of bipolar disorder aren't completely understood, but it often (1) _____ to be hereditary. The first manic or depressive episode of bipolar disorder usually (2) _____ in the teenage years or early adulthood. The symptoms can be subtle and confusing; many people with bipolar disorder are overlooked or misdiagnosed- resulting in unnecessary (3) _____. Since bipolar disorder tends to worsen without treatment, it's important to learn (4) _____ the symptoms look like. Recognizing the problem is the first step to feeling better and getting your life back on (5) _____.

- Question No. 80

Select the most appropriate option for blank (5)

Options :

1. time
2. system
3. platform
4. track
5.

Answer : track

Attempt Mock Test Now

All ixamBee Mock Test are FREE @ www.ixamBee.com