ixamBee
Prepare 50% Faster

- Question No. 1

  In the following question, select the missing number from the given series.

  1, 3, 7, 13, ?, 31

  Options :

  1. 21
  2. 29
  3. 24
  4. 20
  5.

  Answer : 21

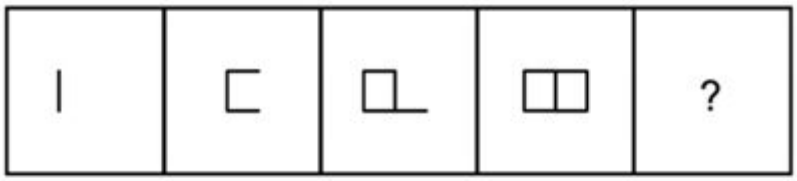

- Question No. 2

  Select the figure that will replace the question mark (?) in the following figure series.

ixamBee
Prepare 50% Faster

1. 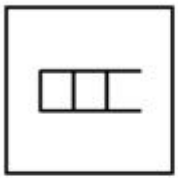

2. 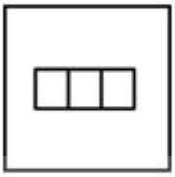

3. 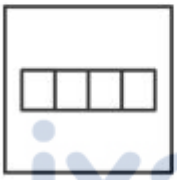

4. 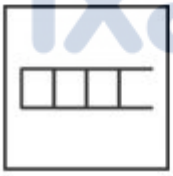

Options :

1. 1
2. 2
3. 3
4. 4
5.

Answer : 1

- Question No. 3

If 10 A 5 B 6 C 2 = 53 and 6 A 4 B 8 C 2 = 28, then 17 A 5 B 18 C 9 =?

Options :

1. 91
2. 87
3. 95
4. 90
5.

Answer : 87

- Question No. 4

In the following question, select the related letters from the given alternatives.

CPO : ANM :: JWX : ?

Options :

1. LER
2. RAA
3. YKA
4. HUV
5.

Answer : HUV

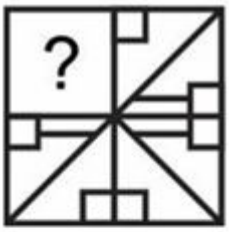

- Question No. 5

Which answer figure will complete the pattern in the question figure? (rotation is not allowed)

1. 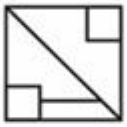

2. 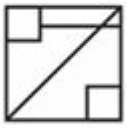

3. 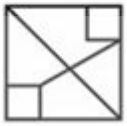

4. 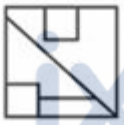

Options :

1. 1
2. 2
3. 3
4. 4
5.

Answer : 1

- Question No. 6

एक परिवार के छः सदस्य X, Y, Z, U, V और W एक वृत्ताकार मेज पर एक-दूसरे की ओर मुख करके बैठे हैं। Z, W के ठीक बाईं ओर बैठा है, और Y, Z के बाईं ओर से दूसरे स्थान पर बैठा है। X, U के बाईं ओर से दूसरे स्थान पर बैठा है। W और X दोनों का नकिटतम पड़ोसी कौन है?

Options :

1. Y
2. U

3. Z
4. V
5.

Answer : V

- Question No. 7

पांच मित्र P, B, C, G ओर H एक वृत्ताकार मेज के चारों ओर केंद्र की ओर मुख करके बैठे हैं। H, C के ठीक दाईं ओर बैठा है। B, H के बाईं ओर से तीसरे स्थान पर बैठा है। P, C का निकटतम पड़ोसी नहीं है। P के ठीक बाईं ओर कौन बैठा है?

Options :

1. H
2. G
3. C
4. B
5.

Answer : H

- Question No. 8

'A × B' का अर्थ है 'A, B का पति है'

'A + B' का अर्थ है 'A, B का भाई है'

'A ÷ B' का अर्थ है 'A, B की बहन है'

'A - B' का अर्थ है 'A, B की पत्नी है'

व्यंजक 'X + Y ÷ Z - A' में X का A से क्या संबंध है?

Options :

1. बेटा
2. पत्नी का भाई
3. बहन का पति

4. भाई

5.

Answer : पत्नी का भाई

- Question No. 9

Arrange the given words in the sequence in which they occur in the dictionary.

1. Lens

2. Lenient

3. Length

4. Lend

5. Lent

Options :

1. 3, 4, 2, 5, 1
2. 3, 4, 5, 2, 1
3. 4, 3, 2, 1, 5
4. 4, 3, 2, 5, 1
5.

Answer : 4, 3, 2, 1, 5

- Question No. 10

In the following question, select the missing number from the given series.

50, 52, 56, 64, 80, ?

Options :

1. 115
2. 112

3. 120

4. 130

5.

Answer : 112

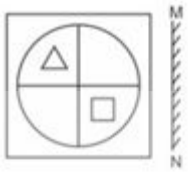

- Question No. 11

Select the correct mirror image of the given figure when the mirror MN is placed to the right side of the figure.

1. 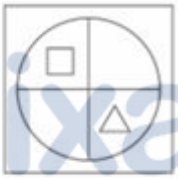

2. 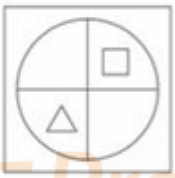

3. 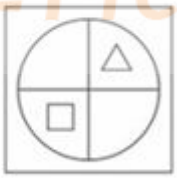

4. 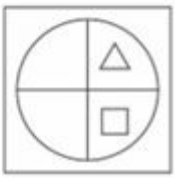

Options :

1. 1

2. 2

3. 3

ixamBee Prepare 50% Faster

4. 4
5.

Answer : 3

- Question No. 12

In a certain code language, 'HEIGHT" is coded as 'FCGDEQ'. What is the code for 'METHOD' in that code language?

Options :

1. KCRELB
2. KCRFMB
3. KCREMA
4. KCRELA
5.

Answer : KCRELA

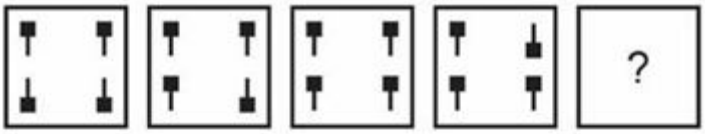

- Question No. 13

In the following question, select the figure which can be placed at the sign of question mark (?) from the given alternatives.

ixamBee Prepare 50% Faster

1. 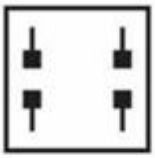

2. 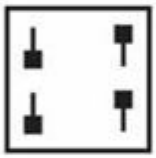

3. 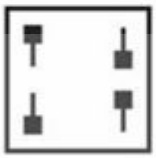

4. 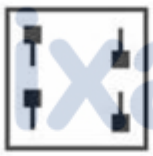

Options :

1. 1
2. 2
3. 3
4. 4
5.

Answer : 1

- Question No. 14

A series is given with one term missing. Select the correct alternative from the given ones that will complete the series.

OP, ON, MN, ML, ?

Options :

1. KL
2. KR
3. KQ
4. KM
5.

Answer : KL

Direction:

निम्नलिखित प्रश्न में कुछ कथन और उन कथनों के आधार पर कुछ निष्कर्ष दिए गए हैं। आपको दिए गए कथनों को सत्य मानना है, चाहे वे सामान्यतः ज्ञात तथ्यों से भिन्न प्रतीत होते हों। सभी निष्कर्षों को ध्यानपूर्वक पढ़िए और निश्चय कीजिए कि दिए गए निष्कर्षों में से कौन-सा निष्कर्ष कथनों का तार्किक रूप से अनुसरण करता है।

- Question No. 15

????

I. कोई A, B नहीं है।

II. कुछ B, P हैं।

????????:

I. कुछ B, A नहीं है।

II. कुछ P, A नहीं है।

Options :

1. कोई भी निष्कर्ष कथनों का अनुसरण नहीं करता है
2. केवल निष्कर्ष I कथनों का अनुसरण करता है
3. केवल निष्कर्ष II कथनों का अनुसरण करता है
4. निष्कर्ष I और II दोनों कथनों का अनुसरण करते हैं
5.

Answer : केवल निष्कर्ष I कथनों का अनुसरण करता है

- Question No. 16

Select the option that is related to the third word in the same way as the second word is related to the first word.

Detective: Clues :: Scientist:?

Options :

1. Experiments
2. Dance
3. Paintings
4. Songs
5.

Answer : Experiments

- Question No. 17

In a certain code language, RING' is coded as 'UMQK'. What is the code for 'SAFE' in that code language?

Options :

1. VEII
2. VEIJ
3. VEJJ
4. VFIT
5.

Answer : VEII

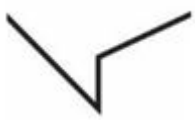

- Question No. 18

From the given option figures, select the one in which the question figure is hidden/embedded. (Rotation is NOT allowed)

1. 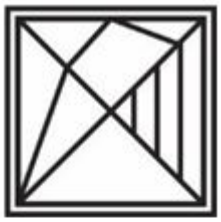

2. 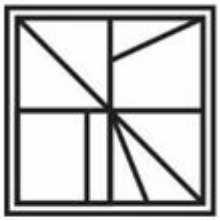

3. 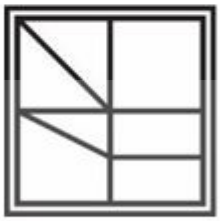

4. 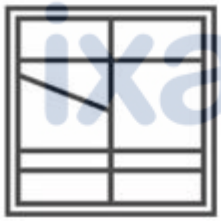

Options :

1. 1
2. 2
3. 3
4. 4
5.

Answer : 2

- Question No. 19

Which of the following groups of letters when sequentially placed from left to right will complete the given series?

aaaa_ bbbbbaaaa_ bbbbb_ aa_abbbbbaaaaabbbbb

Options :

1. bbaa
2. aaaa
3. abab
4. bbbb
5.

Answer : aaaa

- Question No. 20

By Interchanging the given two numbers (not digits) which of the following equation will be not correct?

7 and 3

Options :

1. 9 × 7 + 3 – 4 ÷ 2 = 32
2. 8 ÷ 2 + 9 × 3 – 7 = 64
3. 7 + 3 × 8 – 8 ÷ 2 = 55
4. 7 × 8 – 9 + 3 ÷ 1 = 30
5.

Answer : 7 × 8 – 9 + 3 ÷ 1 = 30

- Question No. 21

शास्त्रीय नृत्य में, निम्नलिखित में से कौन-सा रस "क्रोध" को दर्शाता है?

Options :

1. शांत
2. हास्य
3. रौद्र
4. वीर
5.

Answer : रौद्र

- Question No. 22

"The State shall take steps to separate the judiciary from the executive in the public services of the State." This is mentioned under _____of Constitution of India.

Options :

1. Part V
2. Part IV
3. Part III
4. Part IV A
5.

Answer : Part IV

- Question No. 23

What is the literacy rate among males in India according to the Literacy Rate 2011 census?

Options :

1. 65.46%
2. 39.3%
3. 74.04%
4. 82.14%
5.

Answer : 82.14%

- Question No. 24

The term 'Dhamma' is the Prakrit word that is associated with which of the following rulers of ancient India?

Options :

ixamBee Prepare 50% Faster

1. Chandragupta II
2. Rudradaman
3. Raja Raja Chola I
4. Ashoka
5.

Answer : Ashoka

- Question No. 25

77th Independence Day was celebrated in which of the year?

Options :

1. 2023
2. 2021
3. 2022
4. 2020
5.

Answer : 2023

ixamBee Prepare 50% Faster

- Question No. 26

The Directive Principles of State Policy in the Indian Constitution are primarily aimed at achieving:

Options :

1. Economic inequality
2. Social and economic justice
3. Religious harmony
4. Political stability
5.

Answer : Social and economic justice

ixamBee Prepare 50% Faster

- Question No. 27

The social reformer Raja Ram Mohan Roy is associated with which socio-religious reform movement in India?

Options :

1. Swaminarayan Movement
2. Theosophical Society
3. Arya Samaj
4. Brahmo Samaj
5.

Answer : Brahmo Samaj

- Question No. 28

Which artists have won the Sangeet Natak Akademi Award for contribution to Chhau dance of Seraikella?

Options :

1. Tapan Kumar Pattanayak
2. Diwan Sing Bajeli
3. Narendra Sing Negi
4. Jatin Goswami
5.

Answer : Tapan Kumar Pattanayak

- Question No. 29

Read the following about Green Revolution.

A. The Green Revolution was an endeavour initiated by Norman Borlaug in the 1960s.

B. He is known as the 'Father of Green Revolution' in the world. Identify the CORRECT statement/statements.

Options :

ixamBee Prepare 50% Faster

1. Both A and B
2. Only A
3. Neither A nor B
4. Only B
5.

Answer : Both A and B

- Question No. 30

Who has been appointed as the chairman of MasterCard India from September 2023?

Options :

1. Narendra Singh
2. S.A. Panse
3. Rajnish Kumar
4. Sanjiv Misra
5.

Answer : Rajnish Kumar

ixamBee Prepare 50% Faster

- Question No. 31

The Prime Minister Shri Narendra Modi launched 'Mera Yuva Bharat (MY Bharat) platform for youth of the country on October 31st 2023, at Kartavya Path on the National _____ Day.

Options :

1. Unity
2. Health
3. Sports
4. Youth
5.

Answer : Unity

- Question No. 32

The Socio-Economic and Caste Census (SECC) 2011 conducted by the government of India ranked households in how many categories?

Options :

1. Five
2. Six
3. Three
4. Four
5.

Answer : Three

- Question No. 33

जब एक शटल को हवा में ऊंचा उड़ाया जाता है, तब खिलाड़ी के पास सीधे विरोधी कोर्ट के फर्श पर एक शक्तिशाली ओवरहेड शॉट (overhand shot) लगाने का समय होता है। इसे _____ के नाम से जाना जाता है।

Options :

1. लॉन्ग सर्विस (Long service)
2. रेली (Rally)
3. शॉर्ट सर्विस (Short service)
4. स्मैश (Smash)
5.

Answer : स्मैश (Smash)

- Question No. 34

Read the following about the Revenue expenditure.

A. Revenue Expenditure is expenditure incurred for purposes other than the creation of physical or financial assets of the central government.

B. It relates to those expenses incurred for the normal functioning of the government departments and various services, interest payments on debt incurred by the government, and grants given to state governments and other parties (even though some of the grants may be meant for creation of assets). Identify the INCORRECT statement/statements.

Options :

1. Only A
2. Neither A nor B
3. Only B
4. Both A and B
5.

Answer : Neither A nor B

- Question No. 35

Who of the following singer popularized the Sambalpuri folk song 'Rangabati Rangabati'?

Options :

1. Sunidhi Chauhan
2. Krishna Patel
3. Jonita Gandhi
4. Vani Jairam
5.

Answer : Krishna Patel

- Question No. 36

_____of a substance is the temperature and pressure at which three phases (gas, liquid, and solid) of that substance may coexist in thermodynamic equilibrium.

Options :

1. Allotropic

ixamBee Prepare 50% Faster

2. Triple-point
3. Tri-state
4. Amphibious
5.

Answer : Triple-point

- Question No. 37

During eighth Five year plan, India became a member of the World Trade Organization on 1 January

Options :

1. 1948
2. 1978
3. 1998
4. 1995
5.

Answer : 1995

- Question No. 38

Pool swimming at the Olympic Games takes place inside a _____ meter-long swimming pool divided into eight lanes.

Options :

1. 75
2. 50
3. 100
4. 25
5.

Answer : 50

- Question No. 39

Which of the following won the maximum number of gold medals in the National Games 2023?

Options :

1. Haryana
2. Services
3. Madhya Pradesh
4. Maharashtra
5.

Answer : Maharashtra

- Question No. 40

सतिंबर 2023 में, एक वर्ष के कार्यकाल के लिए प्रेस ट्रस्ट ऑफ इंडिया के निदेशक मंडल (Press Trust of India's Board of Directors) के अध्यक्ष के रूप में किसे चुना गया है?

Options :

1. के.एन. शांत कुमार
2. एम. वी. श्रेयम्स कुमार
3. होर्मुसजी एन. कामा
4. महेंद्र मोहन गुप्ता
5.

Answer : के.एन. शांत कुमार

- Question No. 41

20 लड़कों के एक समूह की औसत आयु 25 वर्ष है। 15 वर्ष की आयु वाला एक लड़का समूह छोड़ देता है। एक नया लड़का समूह में शामिल होता है और समूह की औसत आयु 2 वर्ष बढ़ जाती है। नए लड़के की आयु कितनी है?

Options :

1. 50 वर्ष

2. 57 वर्ष
3. 52 वर्ष
4. 55 वर्ष
5.

Answer : 50 वर्ष

- Question No. 42

The marked price of a cycle is Rs. 2700. If 10 percent discount is given, then what will be the selling price of the cycle?

Options :

1. Rs. 2430
2. Rs. 2500
3. Rs. 2400
4. Rs. 2560
5.

Answer : Rs. 2430

- Question No. 43

Anil and Karan together can do a work in 20 days. Karan and Himanshu together can do the same work in 25 days. Himanshu and Anil together can do the same work in 50 days. In how many days can Himanshu alone do the same work?

Options :

1. 240 days
2. 180 days
3. 250 days
4. 200 days
5.

Answer : 200 days

- Question No. 44

What is the value of 404 ÷ 2 – 1008 ÷ 4 + 5 × 5?

Options :

1. –25
2. –15
3. –18
4. –22
5.

Answer : –25

- Question No. 45

Find the HCF of 84, 126, and 168.

Options :

1. 44
2. 49
3. 40
4. 42
5.

Answer : 42

- Question No. 46

T अकेले एक काम को 90 दनिों में पूरा कर सकता है। उसी काम का 20 प्रतशित भाग कतिने दनिों में पूरा करेगा?

Options :

1. 21 दनि
2. 20 दनि
3. 18 दनि

4. 7 दिन

5.

Answer : 18 दिन

- Question No. 47

The cost of diamond is directly proportional to the square of its weight. The cost of diamond is Rs. 87880. It break into two pieces whose weight are in the ratio of 5: 8. What is the loss incurred because of the breakage?

Options :

1. Rs. 41600
2. Rs. 32600
3. Rs. 52600
4. Rs. 36400
5.

Answer : Rs. 41600

- Question No. 48

An article is sold for Rs. 4400 at a loss of 20 percent. What is the cost price of the article?

Options :

1. Rs. 5500
2. Rs. 5000
3. Rs. 5200
4. Rs. 6200
5.

Answer : Rs. 5500

- Question No. 49

Rs. 9900 is divided among X. Y and Z in the ratio of 7 : 12 : 14 respectively. What is the share of Y?

Options :

1. Rs. 900
2. Rs. 3600
3. Rs. 2100
4. Rs. 4200
5.

Answer : Rs. 3600

- Question No. 50

Which of the following number is divisible by 4?

Options :

1. 1734
2. 2342
3. 4348
4. 1570
5.

Answer : 4348

- Question No. 51

An item is sold for Rs. 4964 after two successive discounts of 30 percent and 10 percent. What is the marked price of the article?

Options :

1. Rs. 7200.47
2. Rs. 7879.36
3. Rs. 7120.46
4. Rs. 6600
5.

Answer : Rs. 7879.36

- Question No. 52

In a class of 40 students, 30 are girls. What is the percentage of boys in the class?

Options :

1. 18%
2. 25%
3. 13%
4. 24%
5.

Answer : 25%

- Question No. 53

The radius of a hemisphere is 3.5 cm. What will be its volume?

Options :

1. 79.24 cm^3
2. 89.83 cm^3
3. 62.38 cm^3
4. 98.89 cm^3
5.

Answer : 89.83 cm^3

- Question No. 54

In a group of 22 men, two men whose average age is 58 years are replaced by two new men. If the average age of the group decreases by 2 years, then what is the average age of two new men?

Options :

1. 37 years
2. 32 years
3. 35 years
4. 36 years
5.

Answer : 36 years

- Question No. 55

The compound interest (compounding half yearly) received on Rs. 2200 for 1.5 years is Rs. 3836.8 What is the rate of interest per annum?

Options :

1. 65 percent
2. 60 percent
3. 80 percent
4. 75 percent
5.

Answer : 80 percent

- Question No. 56

The value of a car depreciates at the rate of 50 percent per annum. If its present value is Rs. 75000, then what was the value of the car 3 years ago?

Options :

1. Rs. 750000
2. Rs. 450000
3. Rs. 600000
4. Rs. 300000
5.

Answer : Rs. 600000

- Question No. 57

Aman goes to his office by car at the speed of 80 km/hr and reaches 10 minutes earlier. If he goes at the speed 30 km/hr. then he reaches 10 minutes late. What will be the speed of the car to reach on time?

Options :

1. 480/11 km/hr
2. 240/6 km/hr
3. 450/7 km/hr
4. 480/13 km/hr
5.

Answer : 480/11 km/hr

- Question No. 59

The Least Common Multiple of two prime numbers x and y, (x

Options :

1. 32
2. 30
3. 38
4. 40
5.

Answer : 32

- Question No. 59

The difference between simple interest on a certain sum at the annual rate of 11 percent for 8 years and 9 years is Rs. 132. What is the sum?

Options :

1. Rs. 1300

ixamBee Prepare 50% Faster

2. Rs. 1450
3. Rs. 1100
4. Rs. 1200
5.

Answer : Rs. 1200

- Question No. 60

A person bought an article and sold it at a loss of 10 percent. If he had bought it for 30 percent less price and sold it for Rs. 20 more, then he would eam a profit of 40 percent. What is the cost price of the article?

Options :

1. Rs. 250
2. Rs. 200
3. Rs. 300
4. Rs. 350
5.

Answer : Rs. 250

ixamBee Prepare 50% Faster

- Question No. 61

Choose the word that means the same as the given word.

Followed

Options :

1. Transgressed
2. Obeyed
3. Claimed
4. Disobliged
5.

Answer : Transgressed

- Question No. 62

Select the sentence with no spelling errors.

Options :

1. I have spent a good bit of my career arguing for the virtues of solitude.
2. I have spent a good bit of my career argueing for the virtues of solitude.
3. I have spent a good bit of my career arguing for the virtues of soletude.
4. I have spent a good bit of my carier arguing for the virtus of solitude.
5.

Answer : I have spent a good bit of my career arguing for the virtues of solitude.

Direction:

Find the part of the given sentence that has an error in it. If there is no error, choose 'No error'.

- Question No. 63

Rashi solved the problem in just 2 minutes; no doubt, she is the smarter of all.

Options :

1. she is the smarter of all
2. Rashi solved the problem in
3. just 2 minutes; no doubt
4. No erro
5.

Answer : she is the smarter of all

Direction:

Select the most appropriate option for the given blank.

- Question No. 64

My brother has _____ missing.

Options :

1. set
2. done
3. gone
4. moved
5.

Answer : gone

Direction:

Select the most appropriate option for the given blank.

- Question No. 65

Some people are _____ trouble in our neighbourhood.

Options :

1. baking
2. causing
3. sinking
4. pouring
5.

Answer : causing

Direction:

Improve the **bold** part of the sentence. Choose "No improvement' as an answer if the sentence is grammatically correct.

- Question No. 66

We have to face **frequently flood** and droughts.

Options :

ixamBee Prepare 50% Faster

1. No improvement
2. frequenter flood
3. frequently floods
4. frequent floods
5.

Answer : frequent floods

- Question No. 67

Select the word segment that substitutes (replaces) the bracketed word segment correctly and completes the sentence meaningfully. Select the option 'no correction required' if the sentence is correct as given.

(Even though rebel chieftains of the) Marathas and Sikhs recognised the Mughal emperor as the supreme authority.

Options :

1. Also rebel chieftains of those
2. Included rebel chieftains of that
3. No correction required
4. Even rebel chieftains of the
5.

ixamBee Prepare 50% Faster

Answer : Even rebel chieftains of the

Direction:
In the following question, out of the given four alternatives, select the alternative which best expresses the meaning of the Idiom Phrase.

- Question No. 68

To sit at someone's feet

Options :

1. To attend upon as someone's disciple
2. To wash someone's feet

ixamBee Prepare 50% Faster

3. To be someone's equal
4. To be proud of someone
5.

Answer : To attend upon as someone's disciple

Direction:

Choose the most appropriate antonym of the **bold** word.

- Question No. 69

Zakir is a fearless and **impetuous** fighter, a former Guantanamo prisoner who earned a reputation for brutality on the battlefield.

Options :

1. eager
2. fierce
3. restive
4. cautious
5.

ixamBee Prepare 50% Faster

Answer : cautious

Direction:

Find the part of the given sentence that has an error in it. If there is no error, choose 'No error'.

- Question No. 70

Kids are always watching what you do and ignore what you says.

Options :

1. Kids are always watching
2. No erro
3. what you says.
4. what you do and ignore

5.

Answer : what you says.

Direction:

Find the part of the given sentence that has an error in it. If there is no error, choose "No error'.

- Question No. 71

Neither of her cousins is readily to try their luck in this game.

Options :

1. No erro
2. Neither of her cousins is
3. luck in this game.
4. readily to try their
5.

Answer : readily to try their

Direction:

Select the incorrectly spelt word from the given sentence.

- Question No. 72

A tool designed for an innocuous purpose can be easily used for the same function but with a far different aplication in mind.

Options :

1. Innocuous
2. Function
3. Aplication
4. Designed
5.

Answer : Aplication

ixamBee Prepare 50% Faster

Direction:

Improve the **bold** part of the sentence. Choose "No improvement as an answer if the sentence is grammatically correct.

- Question No. 73

If the **rained continues**, the river might flood.

Options :

1. rain continues
2. rain were continues
3. No improvement
4. rains continues
5.

Answer : rain continues

Direction:

Choose the idiom/phrase that can substitute the **bold** group of words meaningfully.

ixamBee Prepare 50% Faster

- Question No. 74

Everyone around me has **ignored** my plea.

Options :

1. Let the cat out of the bag
2. Turn a deaf ear
3. Spill the beans
4. Twist my arm
5.

Answer : Turn a deaf ear

Direction:

Select the most appropriate option for the given blank.

ixamBee Prepare 50% Faster

- Question No. 75

She for hours while the train rolled on.

Options :

1. had slumber
2. slumbered
3. slumbers
4. has slumbered
5.

Answer : slumbered

Direction:
Read the passage carefully and select the correct answer for the given blanks out of the four alternatives.

The two, Sudama and Krishna, were (1)_____.To date, their oneness is an example of true friendship ahead of the planet. This is often the rationale why they are remembered (2)_____ the auspicious day of Friendship.

Even after losing touch for several years after finishing their studies together, they did not (3)_____ the hope of meeting again. Sudama always had lord Krishna in his heart and soul and kept (4) _____of him until they met again.

The entire incident when Sudama met Krishna after numerous years is so (5)_____ and unforgettable.

- Question No. 76

Select the most appropriate option for blank (1)

Options :

1. irrevocable
2. inked
3. inseparable
4. insignificant
5.

Answer : inseparable

Direction:
Read the passage carefully and select the correct answer for the given blanks out of the four alternatives.

The two, Sudama and Krishna, were (1)_____.To date, their oneness is an example of true friendship ahead of the planet. This is often the rationale why they are remembered (2)_____ the auspicious day of Friendship.

Even after losing touch for several years after finishing their studies together, they did not (3)_____ the hope of meeting again. Sudama always had lord Krishna in his heart and soul and kept (4) _____of him until they met again.

The entire incident when Sudama met Krishna after numerous years is so (5)_____ and unforgettable.

- Question No. 77

Select the most appropriate option for blank (2)

Options :

1. at
2. on
3. in
4. over
5.

Answer : on

Direction:
Read the passage carefully and select the correct answer for the given blanks out of the four alternatives.

The two, Sudama and Krishna, were (1)_____.To date, their oneness is an example of true friendship ahead of the planet. This is often the rationale why they are remembered (2)_____ the auspicious day of Friendship.

Even after losing touch for several years after finishing their studies together, they did not (3)_____ the hope of meeting again. Sudama always had lord Krishna in his heart and soul and kept (4) _____of him until they met again.

The entire incident when Sudama met Krishna after numerous years is so (5)_____ and unforgettable.

ixamBee
Prepare 50% Faster

- Question No. 78

Select the most appropriate option for blank (3)

Options :

1. leaving
2. leave
3. leaves
4. left
5.

Answer : leave

Direction:
Read the passage carefully and select the correct answer for the given blanks out of the four alternatives.

The two, Sudama and Krishna, were (1)_____.To date, their oneness is an example of true friendship ahead of the planet. This is often the rationale why they are remembered (2)_____ the auspicious day of Friendship.

Even after losing touch for several years after finishing their studies together, they did not (3)_____ the hope of meeting again. Sudama always had lord Krishna in his heart and soul and kept (4) _____of him until they met again.

The entire incident when Sudama met Krishna after numerous years is so (5)_____ and unforgettable.

- Question No. 79

Select the most appropriate option for blank (4)

Options :

1. waiting
2. inspecting
3. thinking
4. sinking
5.

Answer : thinking

Direction:
Read the passage carefully and select the correct answer for the given blanks out of the four alternatives.

The two, Sudama and Krishna, were (1)_____.To date, their oneness is an example of true friendship ahead of the planet. This is often the rationale why they are remembered (2)_____ the auspicious day of Friendship.

Even after losing touch for several years after finishing their studies together, they did not (3)_____ the hope of meeting again. Sudama always had lord Krishna in his heart and soul and kept (4) _____of him until they met again.

The entire incident when Sudama met Krishna after numerous years is so (5)_____ and unforgettable.

- Question No. 80

Select the most appropriate option for blank (5)

Options :

1. collective
2. tormenting
3. touching
4. gruelling
5.

Answer : touching

Attempt Mock Test Now

All ixamBee Mock Test are FREE @ www.ixamBee.com