ixamBee Prepare 50% Faster

- Question No. 1

What should come in place of ? in the given series based on the English alphabetical order?

ICU, FAT, CYS, ZWR, ?

Options :

1. VTR
2. VST
3. WVS
4. WUQ
5.

Answer : WUQ

- Question No. 2

In a certain code language, 'YOU' is coded as '20' and 'LIP' is coded as '44'. What is the code for 'ROB' in the given code language?

Options :

1. 44
2. 46
3. 41
4. 42
5.

Answer : 46

- Question No. 3

In the following number-pairs, the second number is obtained by applying certain mathematical operations to the first number. Select the set in which the numbers are related in the same way as are the numbers of the following sets. (NOTE: Operations should be performed on the whole numbers, without breaking down the numbers into its

constituent digits. E.g. 13-Operations on 13 such as adding / subtracting/multiplying etc. to 13 can be performed. Breaking down 13 into 1 and 3 and then performing mathematical operations on 1 and 3 is not allowed)

7, 13

18, 35

Options :

1. 77, 98
2. 22, 43
3. 32, 64
4. 44, 76
5.

Answer : 22, 43

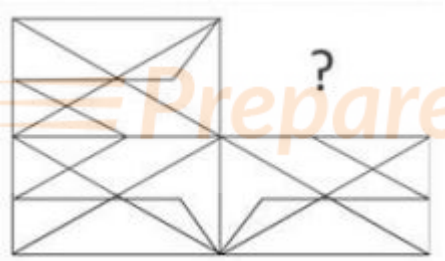

- Question No. 4

Identify the figure that completes the pattern (rotation is NOT allowed).

1. 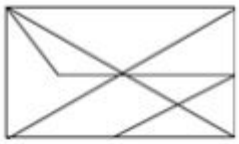

2. 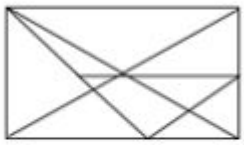

3. 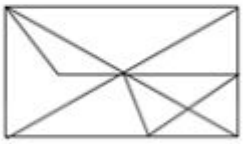

4. 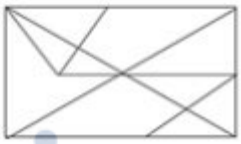

Options :

1. 1
2. 2
3. 3
4. 4
5.

Answer : 1

- Question No. 5

What should come in place of? in the given series based on the English alphabetical order?

TEO, RCM, PAK, NYI, ?

Options :

1. KVH
2. KUH
3. LVG

4. LWG

5.

Answer : LWG

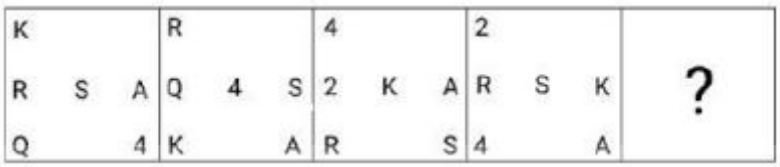

- Question No. 6

Which figure should replace the question mark (?) if the following figure series were to be continued?

1. 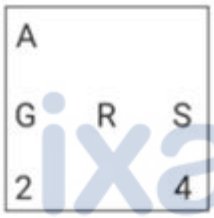

2. 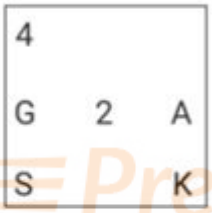

3. 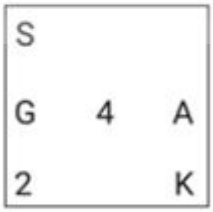

4. 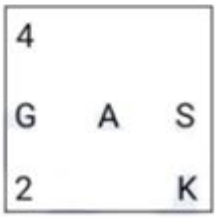

Options :

1. 1

2. 2
3. 3
4. 4
5.

Answer : 3

- Question No. 7

If G means '–', C means '×', D means '+', B means '÷', then what will come in place of the question mark (?) in the following equation?

13 C 8 G 45 B 22 D 2 = ?

Options :

1. 78
2. 62
3. 70
4. 55
5.

Answer : 70

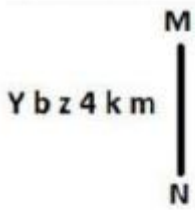

- Question No. 8

Select the correct mirror image of the given figure when the mirror is placed at MN as shown below.

1. 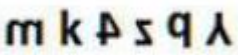

2. 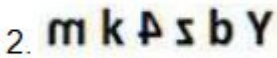

3. 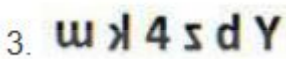

4. 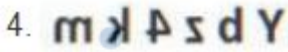

Options :

1. 1
2. 2
3. 3
4. 4
5.

Answer : 4

- Question No. 9

Select the word-pair that best represents a similar relationship to the one expressed in the pair of words given below.

(The words must be considered as meaningful English words and must not be related to each other based on the number of letters/number of consonants/vowels in the word)

Cricket : Pitch

Options :

1. Wrestling : Track
2. Ship : Dock
3. Boxing : Ring
4. Boat : Harbour
5.

Answer : Boxing : Ring

- Question No. 10

The position of how many letters will remain unchanged if each of the letter in the word 'POCKET' is arranged in alphabetical order?

Options :

1. Two
2. Five
3. Three
4. One
5.

Answer : One

- Question No. 11

What should come in place of ? in the given series?

73 75 77 79 81 ?

Options :

1. 82
2. 83
3. 85
4. 84
5.

Answer : 83

- Question No. 12

Seven people, U, M, K, G, B, R and D are sitting in a straight line, facing south. Only two people sit to the left of B. M sits third to the right of G. U is the immediate neighbour of M and B. D sits to the immediate left of K.

Total how many people sit between D and G?

Options :

1. Two
2. Three
3. One
4. Four
5.

Answer : Three

- Question No. 13

What should come in place of? in the given series based on the English alphabetical order?

GUN, DWM, AYL, XAK, ?

Options :

1. VCI
2. VBH
3. UCJ
4. UBI
5.

Answer : UCJ

- Question No. 14

In a certain code language, 'ATOM' is coded as '9613' and 'BOAT' is coded as '1938'. What is the code for 'B' in the given code language?

Options :

1. 9
2. 8
3. 3
4. 1
5.

Answer : 8

Direction:
Read the given statements and conclusions carefully.

You have to take the given statements to be true even if they seem to be at variance from commonly known facts. You have to decide which conclusion's logically follow's from the given statements.

- Question No. 15

Statements: All people are tall. Some tall are buildings. No buildings are clocks.

Conclusion I: Some people are buildings.

Conclusion II: No clocks are buildings.

Options :

1. Only conclusion (II) is follow.
2. Neither conclusion (I) nor (II) is follow.
3. Both conclusions (I) and (II) are follow.
4. Only conclusion (I) is follow.
5.

Answer : Only conclusion (II) is follow.

- Question No. 16

If I stands for '+', 'J' stands for '×', 'K' stands for '÷' and 'L' stands for '–', what will come in place of the question mark (?) in the following equation?

119 I (7J 3) L (50 K 5) L 45 = ?

Options :

1. 85
2. 80
3. 75
4. 70
5.

Answer : 85

- Question No. 17

In the following number-pairs, the second number is obtained by applying certain mathematical operations to the first number. Select the set in which the numbers are related in the same way as are the numbers of the following sets.

53, 90

79, 116

(NOTE: Operations should be performed on the whole numbers, without breaking down the numbers into its constituent digits. E.g. 13-Operations on 13 such as adding /subtracting/multiplying etc. to 13 can be performed. Breaking down

13 into 1 and 3 and then performing mathematical operations on 1 and 3 is not allowed)

Options :

1. 47, 84
2. 31, 94
3. 59, 98
4. 42, 59

5.

Answer : 47, 84

- Question No. 18

What should come in place of '?' in the given series?

11 32 74 158 326 ?

Options :

1. 662
2. 674
3. 625
4. 648
5.

Answer : 662

Direction:
Read the given statements and conclusions carefully.

You have to take the given statements to be true even if they seem to be at variance from commonly known facts.
You have to decide which conclusion's logically follow/s from the given statements.

- Question No. 19

Statements: Some combs are wood. Some wood are tables. Some tables are plastic.

Conclusion I: Some wood are combs.

Conclusion II: All plastic are tables.

Options :

1. Only conclusion (II) is follow.
2. Both conclusions (I) and (II) are follow.
3. Only conclusion (I) is follow.

4. Neither conclusion (I) nor (II) is follow.
5.

Answer : Only conclusion (I) is follow.

- Question No. 20

What should come in place of? in the given series?

23 28 38 53 73 ?

Options :

1. 95
2. 91
3. 101
4. 98
5.

Answer : 98

- Question No. 21

There are 48 students in a class. Their average weight is 48 kg. When one student leaves the class, the average weight reduces by 200 grams. What is the weight of the student who left the class?

Options :

1. 57.4 kg
2. 54.7 kg
3. 45.7 kg
4. 47.5 kg
5.

Answer : 57.4 kg

- Question No. 22

Following marks are obtained by a student in five subjects.

Subjects	Marks (out of 50)
CS	49
History	41
English	49
Science	44
Social Science	47

What is the percentage of marks scored by the student?

Options :

1. 92.5%
2. 45%
3. 93%
4. 92%
5.

Answer : 92%

- Question No. 23

Simplify:

$$3\frac{2}{7} + 3\frac{2}{11} \times 3\frac{1}{7} \div 4\frac{1}{7}$$

Options :

1. 7(54/91)
2. 9(54/91)
3. 5(142/203)
4. 3(54/91)
5.

Answer : 5(142/203)

- Question No. 24

A deposited ₹62,500 at the rate of 8% per annum compounded half yearly, then what is the compound interest at the end of two years?

Options :

1. ₹18,161.12
2. ₹12,171.72
3. ₹10,821.18
4. ₹10,616.16
5.

Answer : ₹10,616.16

- Question No. 25

A man and woman working on alternate days can finish a work in 15 days if the man works on the first day. The same work is finished in 14.5 days if they work on alternate days and if the woman starts on the first day. The work will be finished by a man alone in _____ days.

Options :

1. 25
2. 21
3. 15
4. 22
5.

Answer : 22

- Question No. 26

If the cost price of 12 mangoes is equal to the selling price of 16 mangoes, then the loss percentage is:

Options :

1. 25%
2. 4%
3. 20%
4. 33%
5.

Answer : 25%

- Question No. 27

A boat covers a distance of 65 km downstream in 5 hours while it takes 13 hours to cover the same distance upstream. What is the speed of the boat in still water?

Options :

1. 8 km/h
2. 11 km/h
3. 6 km/h
4. 9 km/h
5.

Answer : 9 km/h

- Question No. 28

There are two varieties of rice. Variety 1 costs 100 per kg and variety 2 costs ₹120 per kg. The vendor mixed both the varieties and sold for ₹121 per kg and gained 10%. Find the ratio of variety 1 to variety 2 rice in the mixture.

Options :

1. 1 : 1
2. 3 : 1
3. 2 : 1
4. 1 : 3
5.

Answer : 1 : 1

ixamBee Prepare 50% Faster

- Question No. 29

The average weight of A, B and C is 43 kg. If the average weight of A and B is 40 kg and that of B and C is 41 kg, then the weight (in kg) of B is?

Options :

1. 41
2. 43
3. 33
4. 37
5.

Answer : 33

- Question No. 30

Vinita obtained an amount of ₹23,340 as simple interest on a certain amount at 15% per annum after 8 years. What was the amount invested by Vinita?

Options :

1. ₹20,450
2. ₹18,650
3. ₹17,490
4. ₹19,450
5.

Answer : ₹19,450

- Question No. 31

The largest three-digit number which gives the same remainder 2 when divided by 3, 5 and 9 is _____.

Options :

1. 980

2. 992

3. 995

4. 990

5.

Answer : 992

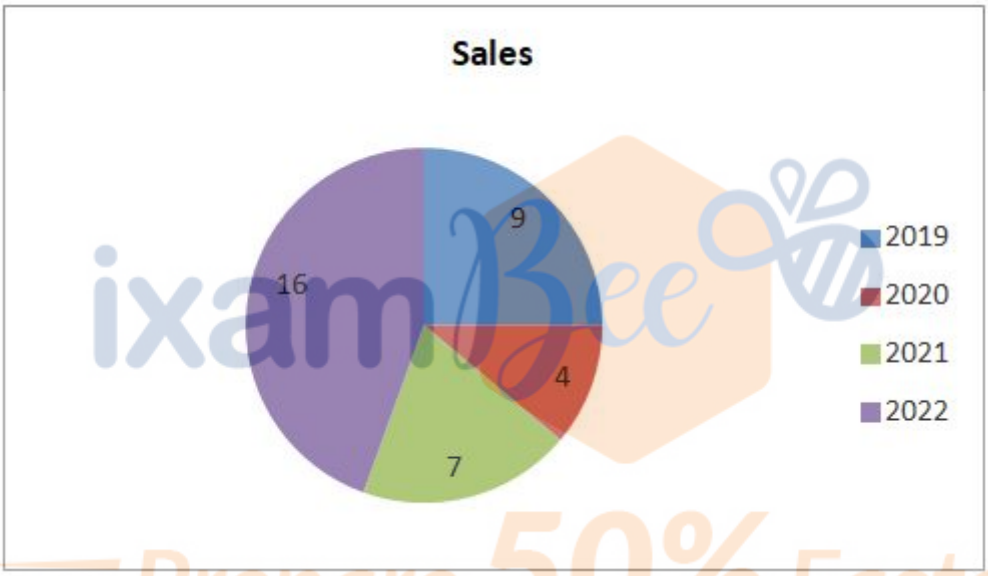

Direction:

Consider the sales of a company in the year 2019, 2020, 2021 and 2022 given in the pie chart.

- Question No. 32

The difference in angles at the centre by sales in 2022 and 2019 is _____ degrees.

Options :

1. 50

2. 80

3. 60

4. 70

5.

Answer : 70

- Question No. 33

A can complete a piece of work in 20 days. B can complete the same work in 36 days. If A and B work together, then the number of days required to complete the work is:

Options :

1. 10(6/7)
2. 12(6/7)
3. 12(1/7)
4. 10(1/7)
5.

Answer : 12(6/7)

- Question No. 34

What is the fourth proportional to 816, 226, 408?

Options :

1. 108
2. 103
3. 113
4. 117
5.

Answer : 113

- Question No. 35

If the price of a product is decreased by 50%, then increased by 50% and then again increased by 50%, what is the net increase percentage in the price?

Options :

1. 13.5%

2. 11.5%
3. 12.5%
4. 9.5%
5.

Answer : 12.5%

- Question No. 36

The marks scored by a student are directly proportional to the time invested in studies. If the student gets 60 marks when he studies 4 hours a day, then how many hours he should use in his studies daily to get 75 marks?

Options :

1. 4.5
2. 5
3. 5.5
4. 6
5.

Answer : 5

- Question No. 37

The distance covered (in km) by a bus in 55 minutes at a speed of 69 km/h is:

Options :

1. 67.75
2. 63.25
3. 65.25
4. 60.75
5.

Answer : 63.25

- Question No. 38

The cost price of an item is ₹4,850. What is the profit percentage (rounded off to 1 decimal place) if it is sold at ₹6,680?

Options :

1. 44.6%
2. 37.7%
3. 39.5%
4. 35.5%
5.

Answer : 37.7%

- Question No. 39

The radius of a cone is 10.5 cm and the area of the curved surface is 396 cm^2. Find it's slant height.

Take π = 22/7

Options :

1. 9 cm
2. 11.5 cm
3. 12 cm
4. 8.5 cm
5.

Answer : 12 cm

- Question No. 40

Find the volume of a cuboid whose dimensions are 12.2 cm, 16 cm and 8.5 cm.

Options :

1. 3072 cm^3
2. 1659.2 cm^3
3. 832 cm^3
4. 1664 cm^3
5.

Answer : 1659.2 cm^3

- Question No. 41

Which Indian Mass Movement began with the famous 'Dandi March' of Mahatma Gandhi?

Options :

1. Civil Disobedience Movement
2. Non-Cooperation Movement
3. Quit India Movement
4. Kheda Movement
5.

Answer : Civil Disobedience Movement

- Question No. 42

Whose autobiography is titled 'An Unsuitable Boy'?

Options :

1. Karan Johar
2. Aditya Chopra
3. Hansal Mehta
4. Sanjay Kapoor
5.

Answer : Karan Johar

ixamBee Prepare 50% Faster

- Question No. 43

The length of the men's kabaddi court is _____ metres.

Options :

1. 10
2. 13
3. 17
4. 15
5.

Answer : 13

- Question No. 44

Who among the following is the author of the book 'The Zoya factor'?

Options :

1. Kiran Desai
2. Sudha Murty
3. Anuja Chauhan
4. Nandini Bajpai
5.

Answer : Anuja Chauhan

- Question No. 45

Who among the following has NOT received the Sangeet Natak Akademi Award 2021 (given in February 2023) for his/her contribution in dance?

Options :

1. Neena Prasad
2. Sumitra Guha

ixamBee Prepare 50% Faster

3. Jayalakshmi Eshwar
4. Thokchom Ibemubi Devi
5.

Answer : Sumitra Guha

- Question No. 46

Which of the following is NOT a Directive Principle based on the ideals of Mahatma Gandhi?

Options :

1. To promote industrialisation in urban areas
2. To organise village Panchayats
3. To prohibit intoxicating drinks and drugs that are injurious to health
4. To promote cottage industries in rural areas
5.

Answer : To promote industrialisation in urban areas

- Question No. 47

Which of the following methods is used to calculate national income by summing up the total incomes earned by individuals and businesses in an economy?

Options :

1. Value-added method
2. Output method
3. Income method
4. Expenditure method
5.

Answer : Income method

- Question No. 48

ixamBee Prepare 50% Faster

What is personal income?

Options :

1. The income earned by individuals and households after taxes and other deductions
2. The total income earned by businesses and corporations in an economy
3. The income earned by individuals through their own business or self-employment
4. The total income earned by individuals and households before taxes and other deductions
5.

Answer : The total income earned by individuals and households before taxes and other deductions

- Question No. 49

Who founded the Hindu reform organisation Brahmo Samaj?

Options :

1. Ramkrishna Paramhans
2. Rabindranath Tagore
3. Atmaram Pandurang
4. Raja Ram Mohan Roy
5.

ixamBee Prepare 50% Faster

Answer : Raja Ram Mohan Roy

- Question No. 50

Whom among the following Indian singers is known as 'Gazal King'?

Options :

1. Manna Dey
2. Mukesh
3. Shailendra
4. Jagjit Singh
5.

Answer : Jagjit Singh

- Question No. 51

Dree Utsav is celebrated in the state of _____.

Options :

1. Arunachal Pradesh
2. Kerala
3. Assam
4. Andhra Pradesh
5.

Answer : Arunachal Pradesh

- Question No. 52

_____ word of Indian dance is derived from a Sanskrit word and literally means 'taking towards'.

Options :

1. Nritta
2. Laasya
3. Taandava
4. Abhinaya
5.

Answer : Nritta

- Question No. 53

Which of the following is an example of the Western Coast Port?

Options :

1. Tuticorin Port

ixamBee Prepare 50% Faster

2. Paradip Port
3. Mumbai Port
4. Vishakhapatnam Port
5.

Answer : Mumbai Port

- Question No. 54

What are the three tiers of the Government in India?

Options :

1. Union government, Judiciary government and Federal government
2. Union government, State Government and Federal Government
3. Union government, State government and Judiciary government
4. Union Government, State Government and Local Government
5.

Answer : Union Government, State Government and Local Government

- Question No. 55

The foundation of Sanchi Stupa was laid by which of the following Kings?

Options :

1. Samudragupta
2. Bimbisara
3. Ashoka
4. Chandragupta Maurya
5.

Answer : Ashoka

- Question No. 56

ixamBee Prepare 50% Faster

During which months do retreating monsoons occur in India?

Options :

1. January and February
2. May and June
3. October and November
4. March and April
5.

Answer : October and November

- Question No. 57

Which is the primary structural component responsible for most of the mechanical strength of the cell wall?

Options :

1. Heparin
2. Glycogen
3. Chitin
4. Cellulose
5.

Answer : Cellulose

- Question No. 58

Ball and spring model of chemical bonds obey:

Options :

1. Hooke's law
2. Charles' law
3. gravitational law
4. Newton's law
5.

Answer : Hooke's law

- Question No. 59

Pandit Janki Prasad was associated with which of the following Gharanas of Kathak?

Options :

1. Banaras
2. Raigarh
3. Jaipur
4. Lucknow
5.

Answer : Banaras

- Question No. 60

In 2023, Ajay Singh, the chief of SpiceJet was appointed as president of which of the following?

Options :

1. FICCI
2. ASSOCHAM
3. CII
4. NASSCOM
5.

Answer : ASSOCHAM

- Question No. 61

Rohit Sharma became the first ever Indian to play how many T20 cricket matches in October 2022?

Options :

1. 300

2. 100
3. 200
4. 400
5.

Answer : 400

- Question No. 62

Which form of Indian dance is said to be 'soft and suitable for female presentation'?

Options :

1. Nritta
2. Taandava
3. Laasya
4. Nritya
5.

Answer : Laasya

- Question No. 63

Which of the following oceans is surrounded by the continent of North America and South America to the east?

Options :

1. Pacific Ocean
2. Atlantic Ocean
3. Indian Ocean
4. Arctic Ocean
5.

Answer : Pacific Ocean

- Question No. 64

The famous 'Pashupatinath Temple' is located in which country from the following?

Options :

1. Nepal
2. Bhutan
3. Maldives
4. Sri Lanka
5.

Answer : Nepal

- Question No. 65

In which of the following years was the first Janjatiya Khel Mahotsav held?

Options :

1. 2023
2. 2021
3. 2020
4. 2022
5.

Answer : 2023

- Question No. 66

Select the option that can be used as a one-word substitute for the given group of words.

One who does not believe in the existence of God

Options :

1. Atheist
2. Priest
3. Monk

ixamBee Prepare 50% Faster

4. Believer
5.

Answer : Atheist

- Question No. 67

Select the most appropriate option that can rectify the **bold** segment in the given sentence. If there is no need to rectify it, select 'no rectification needed'.

You are the **beautiful** woman I have ever seen.

Options :

1. no rectification needed
2. more beautiful
3. beauty
4. most beautiful
5.

Answer : most beautiful

ixamBee Prepare 50% Faster

- Question No. 68

Choose the option which best expresses the meaning of the given idiom.

By fair means or foul

Options :

1. To work without planning
2. To find difficulty in completing some work
3. To get one's way with honesty or dishonesty
4. To provoke someone into quarrelling
5.

Answer : To get one's way with honesty or dishonesty

ixamBee Prepare 50% Faster

- Question No. 69

The following sentence has been split into four segments. Identify the segment that contains a grammatical error.

My younger daughter, / Kanu prefer / dark chocolate / to yoghurt.

Options :

1. dark chocolate
2. My younger daughter
3. Kanu prefer
4. to yoghurt
5.

Answer : Kanu prefer

- Question No. 70

Choose the sentence that contains an error.

Options :

1. I saw a movie that was directed by Steven Spielberg.
2. She is the only person who can solve this difficult math problem.
3. He is an lawyer who works for a prestigious law firm.
4. The Great Wall of China is a popular tourist attraction.
5.

Answer : He is an lawyer who works for a prestigious law firm.

- Question No. 71

Parts of the following sentence have been given as options. Select the option that contains an error.

Ishita will playing Tennis for her favourite team.

Options :

1. will playing
2. Tennis for
3. her favourite team
4. Ishita
5.

Answer : will playing

- Question No. 72

Select the most appropriate option that can substitute the **bold** segment in the given sentence.

He **apologised in her** silently before he pushed deeper into her thoughts.

Options :

1. apologise in her
2. apologised with her
3. apologised of her
4. apologised to her
5.

Answer : apologised to her

- Question No. 73

Select the correctly spelt word.

Options :

1. Bihavior
2. Behavier
3. Behaviour
4. Behaveor
5.

Answer : Behaviour

ixamBee Prepare 50% Faster

- Question No. 74

Select the most appropriate synonym of the given word.

Obvious

Options :

1. Clear
2. Murky
3. Ambiguous
4. Opaque
5.

Answer : Clear

- Question No. 75

Select the most appropriate meaning of the given idiom.

As phony as a three-dollar bill

Options :

1. Something that is attractive
2. Something that is genuine
3. Something that is disgusting
4. Something that is fake
5.

Answer : Something that is disgusting

- Question No. 76

Select the most appropriate option to fill in the blank.

They are going to give me a lovely present, but I cannot ____ what it will be.

Options :

1. give
2. gist
3. guess
4. guest
5.

Answer : guess

- Question No. 77

Select the INCORRECTLY spelt word.

Options :

1. Important
2. Maintanance
3. Friend
4. Rhythm
5.

Answer : Maintanance

- Question No. 78

Select the most appropriate synonym of the given word.

Determined

Options :

1. Flexible
2. Famous
3. Decisive
4. Elevated
5.

Answer : Decisive

- Question No. 79

Select the most appropriate synonym of the **bold** word.

Ray was **cynical** about love.

Options :

1. prolific
2. obese
3. trusting
4. pessimistic
5.

Answer : pessimistic

- Question No. 80

Select the option that rectifies the spelling of the **bold** word in the given sentence.

The company sent out a **questionaire** to its employees to gather feedback on their work environment.

Options :

1. questioneire
2. questionnaire
3. questionnire
4. questionaiare
5.

Answer : questionnaire

- Question No. 81

Select the option that can be used as a one-word substitute for the given group of words.

A person who feeds on human flesh

Options :

1. Cannibal
2. Carnivore
3. Nudge
4. Omnivore
5.

Answer : Cannibal

- Question No. 82

Select the most appropriate option that can substitute the **bold** segment in the given sentence. If there is no need to substitute it, select 'No substitution required'.

Larger emissions of greenhouse gases **lead to higher concentrations** in the atmosphere.

Options :

1. leaded to higher concentrations
2. have lead to higher concentrations
3. is lead to higher concentrations
4. No substitution required
5.

Answer : No substitution required

- Question No. 83

Select the most appropriate meaning of the **bold** idiom.

Ramesh always **blows his own trumpet**.

Options :

1. praises himself

ixamBee Prepare 50% Faster

2. criticises himself
3. does his own work
4. depends on others
5.

Answer : praises himself

- Question No. 84

Select the most appropriate meaning of the **bold** idiom.

He was **on cloud nine** when he got admission in Cambridge University.

Options :

1. involved in useless journey
2. very happy
3. unsettled
4. available to be called to go to work
5.

Answer : very happy

ixamBee Prepare 50% Faster

- Question No. 85

Select the option that can be used as a one-word substitute for the given group of words.

An examination of a body after death

Options :

1. Post room
2. Post death
3. Post partum
4. Post mortem
5.

Answer : Post mortem

ixamBee Prepare 50% Faster

Direction:
In the following passage some words have been deleted. Fill in the blanks with the help of the alternatives given. Select the most appropriate option for each number.

One of the (86)_____ tragedies is seeing someone with incredible talent get (87)_____ because he or she lacks some basic skills. This book (88)_____ the number one reason executives derail, and it provides extremely helpful tools to operate in a fast-paced, resultoriented environment. I am impressed by how insightful, (89)_____, well organised and focused it is. It will surely help one (90)_____ several difficult situations.

- Question No. 86

Select the most appropriate option to fill in blank number 86.

Options :

1. more great
2. great
3. greater
4. greatest
5.

Answer : greatest

Direction:
In the following passage some words have been deleted. Fill in the blanks with the help of the alternatives given. Select the most appropriate option for each number.

One of the (86)_____ tragedies is seeing someone with incredible talent get (87)_____ because he or she lacks some basic skills. This book (88)_____ the number one reason executives derail, and it provides extremely helpful tools to operate in a fast-paced, resultoriented environment. I am impressed by how insightful, (89)_____, well organised and focused it is. It will surely help one (90)_____ several difficult situations.

- Question No. 87

Select the most appropriate option to fill in blank number 87.

Options :

1. uplifted
2. damaged
3. derailed
4. channelised
5.

Answer : derailed

Direction:
In the following passage some words have been deleted. Fill in the blanks with the help of the alternatives given. Select the most appropriate option for each number.

One of the (86)_____ tragedies is seeing someone with incredible talent get (87)_____ because he or she lacks some basic skills. This book (88)_____ the number one reason executives derail, and it provides extremely helpful tools to operate in a fast-paced, resultoriented environment. I am impressed by how insightful, (89)_____, well organised and focused it is. It will surely help one (90)_____ several difficult situations.

- Question No. 88

Select the most appropriate option to fill in blank number 88.

Options :

1. demeans
2. devours
3. addresses
4. neglects
5.

Answer : addresses

Direction:
In the following passage some words have been deleted. Fill in the blanks with the help of the alternatives given. Select the most appropriate option for each number.

One of the (86)_____ tragedies is seeing someone with incredible talent get (87)_____ because he or she lacks some basic skills. This book (88)_____ the number one reason executives derail, and it provides extremely helpful tools to operate in a fast-paced, resultoriented environment. I am impressed by how insightful,

ixamBee Prepare 50% Faster

(89)_____, well organised and focused it is. It will surely help one (90)_____ several difficult situations.

- Question No. 89

Select the most appropriate option to fill in blank number 89.

Options :

1. sophisticated
2. pessimistic
3. cumbersome
4. readable
5.

Answer : readable

Direction:
In the following passage some words have been deleted. Fill in the blanks with the help of the alternatives given. Select the most appropriate option for each number.

One of the (86)_____ tragedies is seeing someone with incredible talent get (87)_____ because he or she lacks some basic skills. This book (88)_____ the number one reason executives derail, and it provides extremely helpful tools to operate in a fast-paced, resultoriented environment. I am impressed by how insightful, (89)_____, well organised and focused it is. It will surely help one (90)_____ several difficult situations.

- Question No. 90

Select the most appropriate option to fill in blank number 90.

Options :

1. condemn
2. salvage
3. reject
4. discourage
5.

Answer : salvage

Attempt Mock Test Now

All ixamBee Mock Test are FREE @ www.ixamBee.com