ixamBee
Prepare 50% Faster

- Question No. 1

Select the option in which the numbers are related in the same way as are the numbers in the given set.

(15, 48, 98)

Options :

1. (21, 66, 134)
2. (18, 58, 101)
3. (24, 74, 150)
4. (17, 55, 105)
5.

Answer : (21, 66, 134)

- Question No. 2

Select the option that is related to the third letter-cluster in the same way as the second letter-cluster is related to the first letter-cluster.

IMR : VRM :: FJO : ?

Options :

1. TPJ
2. TRL
3. SOJ
4. TPK
5.

Answer : SOJ

- Question No. 3

Select the combination of letters that when sequentially placed in the blanks of the given series will complete the series.

E J _ F K _ _ _ Q H _ _ I _ S

Options :

1. RLMOPGN
2. GOMRNLP
3. OPGLMRN
4. PGRNMOL
5.

Answer : OPGLMRN

- Question No. 4

If 'ORCHID' is known as 'DAISY', 'DAISY' is known as 'LOTUS', 'LOTUS' is known as 'JASMINE' and 'JASMINE' is known as 'TULIP', then what is the national flower of India?

Options :

1. DAISY
2. TULIP
3. LOTUS
4. JASMINE
5.

Answer : JASMINE

- Question No. 5

Four letter-clusters have been given, out of which three are alike in some manner and one is different. Select the letter-cluster that is different.

Options :

1. ABEJ
2. UCGK
3. OPSX
4. EFIN
5.

Answer : UCGK

- Question No. 6

In a certain code language, 'DECK' is written as 'EGFO'. How will 'FINDER' be written in that language?

Options :

1. GJODFS
2. GKQHJX
3. GKPFGU
4. GHOGIX
5.

Answer : GKQHJX

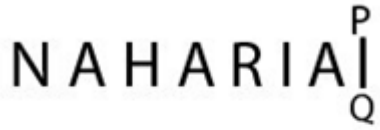

- Question No. 7

ixamBee
Prepare 50% Faster

Select the correct mirror image of the given combination when the mirror is placed at 'PQ' as shown.

A 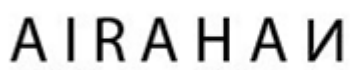

B 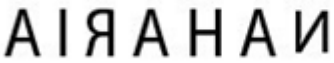

C 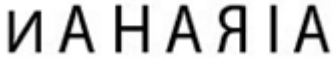

D 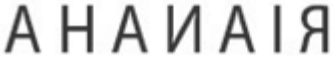

Options :

1. A
2. B
3. C
4. D
5.

Answer : B

- Question No. 8

Anuj's salary is twice the salary of Manoj. Ramnathan's salary is half the salary of Vikram. Manoj's salary is ₹15,000 less than the salary of Ramnathan. If the salary of Anuj is ₹20,000, what is the total salary of all the four persons?

Options :

1. ₹1,30,000
2. ₹1,00,000
3. ₹1,05,000
4. ₹1,15,000
5.

Answer : ₹1,05,000

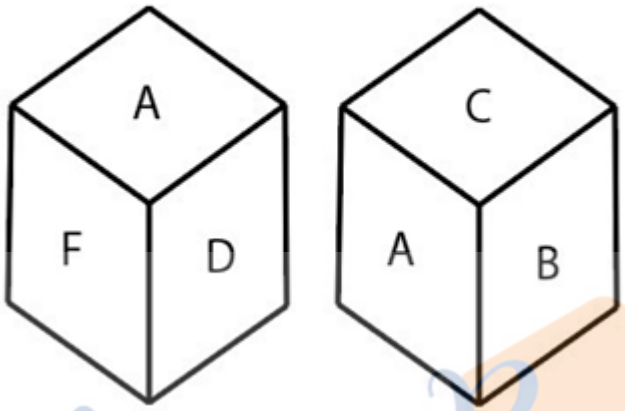

- Question No. 9

Two different positions of the same dice are shown, the six faces of which are marked with the letters A to F. Select the lette will be on the face opposite to the one having A.

Options :

1. C
2. B
3. E
4. F
5.

Answer : E

- Question No. 10

If '−' stands for '÷', '+' stands for '×', '÷' stands for '−' and '×' stands for '+', then 80 − 20 + 10 ÷ 8 × 10 is equal to:

Options :

1. 42
2. 45
3. 78
4. 68

5.

Answer : 42

- Question No. 11

In a code language, SHOT is coded as 3881540. How will WINE be coded in that language?

Options :

1. 4615137
2. 3231592
3. 4610412
4. 4691410
5.

Answer : 4691410

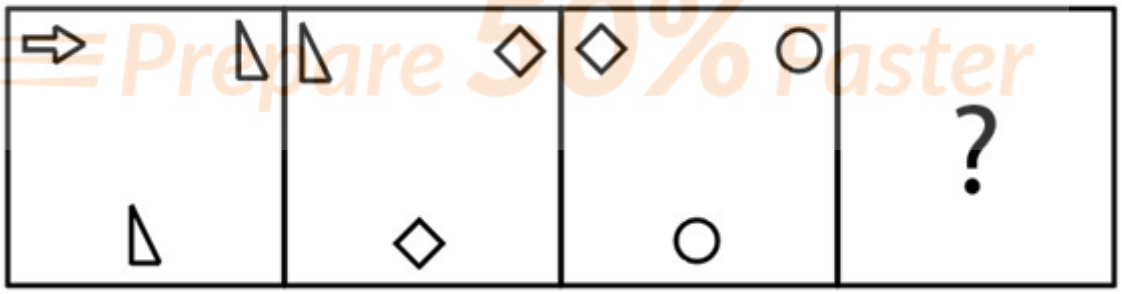

- Question No. 12

Select the figure from among the given options that can replace the question mark(?) in the following series.

A 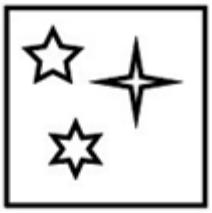

B 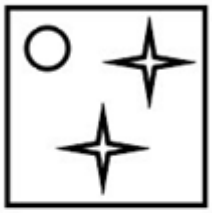

C 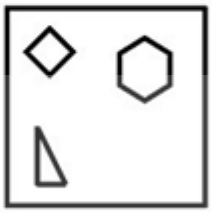

D 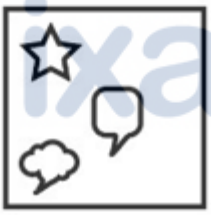

Options :

1. A
2. B
3. C
4. D
5.

Answer : B

- Question No. 13

ixamBee
Prepare 50% Faster

Select the option in which the given figure is embedded (rotation is NOT allowed).

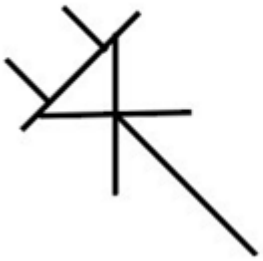

A

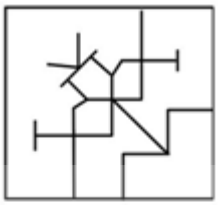

B

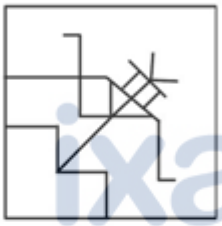

C

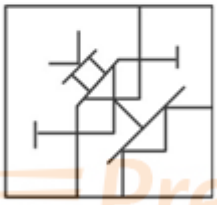

D

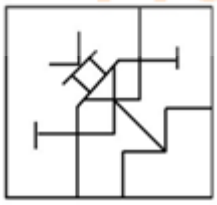

Options :

1. A
2. B
3. C
4. D
5.

Answer : D

- Question No. 14

Select the number from among the given options that can replace the question mark (?) in the following series.

5, 7, 14, 16, 32, ?

Options :

1. 34
2. 48
3. 36
4. 64
5.

Answer : 34

- Question No. 15

Select the option that is related to the third word in the same way as the second word is related to the first word.

Dog : Bark :: Bird : ?

Options :

1. Chirp
2. Croak
3. Bleat
4. Growl
5.

Answer : Chirp

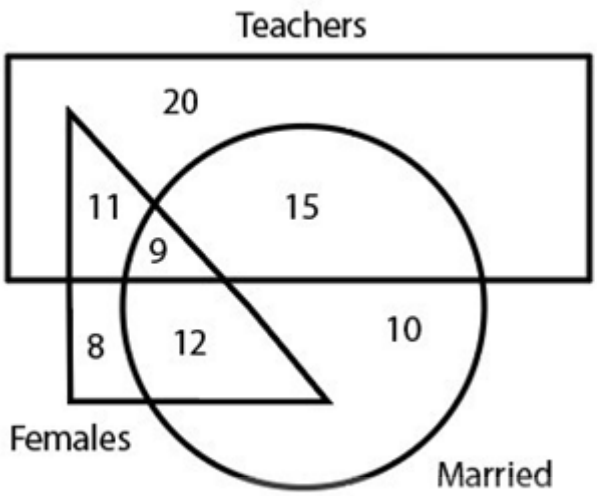

- Question No. 16

Study the given diagram carefully and answer the question that follows.

What is the number of female teachers who are NOT married?

Options :

1. 8
2. 11
3. 12
4. 9
5.

Answer : 11

- Question No. 17

Select the correct option that indicates the arrangement of the given words in the order in which they appear in an English dictionary.

1. Species

2. Specify

3. Special

4. Specific

5. Speaker

Options :

1. 1, 5, 3, 2, 4
2. 5, 3, 1, 4, 2
3. 1, 5, 3, 4, 2
4. 3, 1, 5, 4, 2
5.

Answer : 5, 3, 1, 4, 2

- Question No. 18

Read the given statements and conclusions carefully. Assuming that the information given in the statements is true, even if it appears to be at variance with commonly known facts, decide which of the given conclusions logically follow(s) from the statements.

Statements:

1. All cities are villages.

2. No country is a city.

Conclusions:

I. No country is a village.

II. No village is a city.

Options :

1. Neither conclusion I nor II follows
2. Only conclusion I follows
3. Only conclusion II follows
4. Both the conclusions follow
5.

Answer : Neither conclusion I nor II follows

ixamBee Prepare 50% Faster

- Question No. 19

Six friends, P, Q, R, S, T and U, are sitting around a circular table, facing the centre of the table. P is second to right of S. Q is sitting to the immediate left of T. P is sitting between R and U. S is sitting to the immediate left of R. Who is sitting between P and S?

Options :

1. T
2. R
3. U
4. Q
5.

Answer : R

- Question No. 20

Six members (A, B, C, D, E, and F) of a family decide to have a family photo taken, and are sitting on a bed to be photographed. B is to the right of D, A is between F and C. E is standing at one of the ends and is second to the left of A. F always wants to stand next to D. Who is third from the left in the photograph?

Options :

1. C
2. F
3. A
4. D
5.

Answer : A

- Question No. 21

A is the husband of B, C is the mother-in-law of B, D is the father of A, E is the mother of D, F is the mother of C and G. If H is the father of D, then what is the relation of H with E?

Options :

1. Father-in-law
2. Brother
3. Husband
4. Father
5.

Answer : Husband

- Question No. 22

Select the number from among the given options that can replace the question mark (?) in the following series. 20, 21, 25, 34, ?, 75

Options :

1. 45
2. 51
3. 55
4. 50
5.

Answer : 50

- Question No. 23

Select the option that is related to the third number in the same way as the second number is related to the first number. 10 : 109 :: 12 : ?

Options :

1. 129
2. 136
3. 139
4. 132

5.

Answer : 129

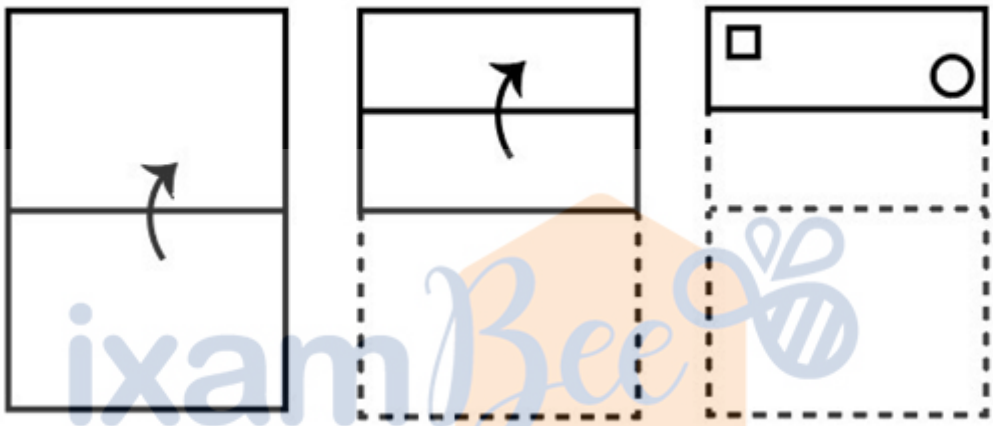

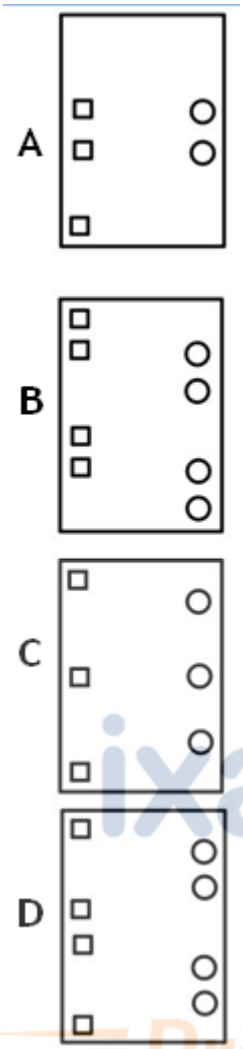

- Question No. 24

The sequence of folding a piece of paper and the manner in which the folded paper has been cut is shown in the f figures. How would this paper look when unfolded?

Options :

1. A
2. B
3. C
4. D
5.

Answer : D

- Question No. 25

Select the letter-cluster from among the given options that can replace the question mark (?) in the following series. NIR, JGN, FEJ, ?

Options :

1. BCF
2. DDF
3. CDE
4. ADE
5.

Answer : BCF

- Question No. 26

Which of the following dance forms is NOT a classical dance form?

Options :

1. Kuchipudi
2. Odissi
3. Burrakatha
4. Manipuri
5.

Answer : Burrakatha

- Question No. 27

What is the shallowest part of an ocean showing an average gradient of 1° or even less called?

Options :

1. Continental slope
2. Deep sea plain
3. Continental shelf
4. Oceanic trench
5.

Answer : Continental shelf

ixamBee Prepare 50% Faster

- Question No. 28

Where did table tennis originate from?

Options :

1. China
2. England
3. India
4. Japan
5.

Answer : England

- Question No. 29

How much water carried by the Indus river system can India use under the Indus water treaty (1960)?

Options :

1. 20%
2. 15%
3. 10%
4. 25%
5.

Answer : 20%

- Question No. 30

Which of the following states hosts the annual Surajkund crafts fair?

Options :

1. Uttar Pradesh
2. Himachal Pradesh
3. Haryana

ixamBee Prepare 50% Faster

4. Uttarakhand
5.

Answer : Haryana

- Question No. 31

Who among the following won the 'Gulbenkian Prize for Humanity' in 2020?

Options :

1. Imran Khan
2. Narendra Modi
3. S Hussain Zaidi
4. Greta Thunberg
5.

Answer : Greta Thunberg

- Question No. 32

Having opened its Twitter account in _____, the Reserve Bank of India had more than 1 million followers on its official Twitter handle by November 2020.

Options :

1. July 2016
2. April 2014
3. October 2018
4. January 2012
5.

Answer : January 2012

- Question No. 33

ixamBee Prepare 50% Faster

In August 2020, two coastal villages of which of the following states were declared 'Tsunami Ready' by the Intergovernmental Oceanographic Commission of UNESCO for their overall preparedness to face the calamity?

Options :

1. Kerala
2. Karnataka
3. Gujarat
4. Odisha
5.

Answer : Odisha

- Question No. 34

What is NOT true about the livestock sector as per the Economic Survey of India 2020?

Options :

1. Livestock sector has been growing at a Compound Annual Growth Rate (CAGR) of 7.9 per cent during last five years.
2. Livestock has a potential to replace the agricultural sector.
3. Livestock income has become an important secondary source of income for millions of rural families.
4. It has assumed an important role in achieving the goal of doubling farmer's income.
5.

Answer : Livestock has a potential to replace the agricultural sector.

- Question No. 35

Who among the following was the court poet of Alauddin Khilji who wrote the famous poem 'Hasht-Bihisht'?

Options :

1. Amir Khusrau
2. Chand Bardai
3. Agha Hasan Amanat

4. Harisena
5.

Answer : Amir Khusrau

- Question No. 36

Which among the following methods do most Indian households use for obtaining safe drinking water?

Options :

1. Freezing
2. Storing
3. Recycling
4. Boiling
5.

Answer : Boiling

- Question No. 37

In which of the following oceans is Torres Strait located?

Options :

1. Indian Ocean
2. Arctic Ocean
3. Atlantic Ocean
4. Pacific Ocean
5.

Answer : Pacific Ocean

- Question No. 38

Which of the following Indian sport shooters won the gold medal in the 10 metre air pistol event in 2019?

ixamBee Prepare 50% Faster

Options :

1. Saurabh Chaudhary
2. Apurvi Chandela
3. Anjali Bhagwat
4. Heena Sidhu
5.

Answer : Saurabh Chaudhary

- Question No. 39

Who among the following is the ex-officio chairperson of the National Disaster Management Authority

Options :

1. President
2. Home Minister
3. Prime Minister
4. Vice President
5.

Answer : Prime Minister

- Question No. 40

To whom was the 'I-League' trophy handed in 2019-20?

Options :

1. United Sikkim
2. East Bengal
3. Mohun Bagan
4. Dempo Goa
5.

Answer : Mohun Bagan

ixamBee Prepare 50% Faster

- Question No. 41

When carbon dioxide is increased in the atmosphere, it leads to _____.

Options :

1. global warming
2. air pressure
3. conservation
4. rains
5.

Answer : global warming

- Question No. 42

What is the other name for Riboflavin?

Options :

1. Vitamin B2
2. Vitamin A
3. Vitamin D
4. Vitamin C
5.

Answer : Vitamin B2

- Question No. 43

Gandhiji organised a satyagraha among cotton mill workers at Ahmedabad in the year _____.

Options :

1. 1921
2. 1918
3. 1929

4. 1915
5.

Answer : 1918

- Question No. 44

The Taj Mahal is located in the city of Agra on the banks of the river_____.

Options :

1. Chambal
2. Ganga
3. Yamuna
4. Ghaghara
5.

Answer : Yamuna

- Question No. 45

According to the World Bank's Logistics Performance Index, among other countries India ranked _____ in 2018, up from the 54th rank in 2014.

Options :

1. 44th
2. 46th
3. 40th
4. 52nd
5.

Answer : 44th

- Question No. 46

Prime Minister of India Narendra Modi and Prime Minister of Bhutan Lotay Tshering virtually launched _____ to allow Bhutanese cardholders to access RuPay network in India.

Options :

1. RuPay International Card
2. One Nation One Card
3. RuPay card Phase I
4. RuPay card Phase II
5.

Answer : RuPay card Phase II

- Question No. 47

Article _____ of the Constitution of India lays down that the State shall endeavour to secure for the citizens a uniform civil code throughout the territory of India.

Options :

1. 44
2. 49
3. 42
4. 40
5.

Answer : 44

- Question No. 48

Who is the author of the book 'An Era of Darkness: The British Empire in India'?

Options :

1. Shashi Tharoor
2. Mira Nair
3. Arun Jaitley

4. Chetan Bhagat
5.

Answer : Shashi Tharoor

- Question No. 49

Which of the following agreements between India and Pakistan is also known as the 'Nehru-Liaquat Agreement'?

Options :

1. Agreement between India and Pakistan regarding resumption of rail traffic
2. Agreement between India and Pakistan regarding security and rights of minorities
3. Agreement between India and Pakistan relating to air services
4. Agreement for avoidance of double taxation between India and Pakistan
5.

Answer : Agreement between India and Pakistan regarding security and rights of minorities

- Question No. 50

The value of all final goods and services produced within a country is called the:

Options :

1. GDP
2. VAT
3. IMR
4. GST
5.

Answer : GDP

- Question No. 51

A man travelled a distance of 47 km in 6 hours. He travelled panly on foot at a speed of 6(1/2) km/h and the rest on bicycle at a speed of 8(1/2)km/h. The distance travelled (in km) on bicycle is:

Options :

1. 17 km
2. 13 km
3. 30 km
4. 13 km
5.

Answer : 13 km

- Question No. 52

The simple interest on a certain sum of money at the rate of 7.5% p.a. for 8 years is ₹4,080. At what rate of interest can the same amount of interest be received on the same sum for 5 years?

Options :

1. 10.5%
2. 12%
3. 11%
4. 9%
5.

Answer : 12%

- Question No. 53

A sum was put at simple interest at a certain rate for 2 years. If it had been put at 4% higher rate, it would have fetched ₹480 more. Find the sum

Options :

1. ₹ 6,000
2. ₹ 5,000
3. ₹ 6,500
4. ₹ 5,900

5.

Answer : ₹ 6,000

- Question No. 54

The valueof2 of5− 1/2 −[4÷2− 1/3 −{3/4−(5− 1/2 − 3/4)}]is :

Options :

1. 1/6
2. 10/3
3. 7/6
4. 13/2
5.

Answer : 10/3

- Question No. 55

The value of {5 − 5 ÷ (10 − 12) × 8 + 9} × 3 + 5 + 5 × 5 ÷ 5 of 5 is:

Options :

1. 57
2. 114
3. 102
4. 108
5.

Answer : 108

- Question No. 56

A can complete 40% of a work in 6 days and B can complete 33(1/3)% of the same work in 8 days. They work together for 8 days. C alone completes the remaining work in 4 days. A and C together will complete the same work in:

Options :

1. 13(1/8) days
2. 12 days
3. 9 days
4. 10 days
5.

Answer : 10 days

- Question No. 57

The length, breadth and height of a solid cuboidal box are in the ratio 7 : 5 : 3 and its total surface area is $11502cm^2$. Its breadth is:

Options :

1. 27 cm
2. 56 cm
3. 81 cm
4. 45 cm
5.

Answer : 45 cm

- Question No. 58

The average age of 26 smdents in a class is 15 years. If teacher's age is included in it, then the average will increase by one. What is the teacher's age (in years)?

Options :

1. 38
2. 40
3. 42
4. 33

5.

Answer : 42

- Question No. 59

Find the greatest number of four digits which is divisible by 14, 30 and 42.

Options :

1. 9780
2. 9880
3. 9870
4. 9098
5.

Answer : 9870

- Question No. 60

A man sold 30 articles for ₹100 and gained 20%. The number of articles he bought for ₹100 was:

Options :

1. 28
2. 24
3. 36
4. 32
5.

Answer : 36

- Question No. 61

A money lender finds that due to a fall in the annual rate of interest from 10% to 8(3/4)%, his year's income diminishes by ₹84.50. Find his capital.

Options :

1. ₹ 7,660
2. ₹ 6,940
3. ₹ 6,760
4. ₹ 7,460
5.

Answer : ₹ 6,760

- Question No. 62

On selling an anicle for ₹984, Arnn loses 18%. In order to gain 15%, he must sell it for:

Options :

1. ₹ 1,440
2. ₹ 1,132
3. ₹ 1,265
4. ₹ 1,380
5.

Answer : ₹ 1,380

- Question No. 63

Find the unknown value of' x' in the proportion $$(5x + 1) : 3 = (x + 3) : 7

Options :

1. 1/8
2. 1/14
3. 1/17
4. 1/16
5.

Answer : 1/16

- Question No. 64

Jagat Singh sold an article for ₹6,000 and incurred a loss. Had be sold it for ₹7,400, his profit would have been 2/3 of the amount of loss that he incurred. At what price should he sell it to gain 25% profit?

Options :

1. ₹ 8,550
2. ₹ 7,500
3. ₹ 8,500
4. ₹ 7,550
5.

Answer : ₹ 8,550

- Question No. 65

The ratio of three numbers is 3 : 5 : 4 and the sum of their squares is 11250. Find the sum of the numbers .

Options :

1. 180
2. 150
3. 225
4. 165
5.

Answer : 180

- Question No. 66

A car is moving at a uniform speed of 35 km/h. What is the time it takes to cover 140 km?

Options :

1. 300 minutes
2. 240 minutes

3. 250 minutes
4. 200 minutes
5.

Answer : 240 minutes

- Question No. 67

Two candidates are contesting in an election. All votes are valid votes. A candidate who gets 38% of votes is rejected by 28,800 votes. The total number of votes polled is:

Options :

1. 1,15,000
2. 1,50,000
3. 1,32,000
4. 1,20,000
5.

Answer : 1,20,000

- Question No. 68

The average age of 66(2/3)% of the number of children in a group is 13 years. The average age of all the children in the group is 14.5 years. What is the average age (in years) of the remaining children?

Options :

1. 16.5
2. 15
3. 13.5
4. 17.5
5.

Answer : 17.5

- Question No. 69

If decreasing 90 by k% gives ihe same result as increasing 60 by k%, then k% of 120 is how much per cent of [(K + 20)% of 150]

Options :

1. 76.42
2. 40
3. 60
4. 45
5.

Answer : 40

- Question No. 70

After getting two successive discounts, Seema got a shirt at ₹153, for which the marked price was ₹200. If the second discount was 15%, the first discount was:

Options :

1. 20 %
2. 25 %
3. 10 %
4. 15 %
5.

Answer : 10 %

- Question No. 71

If the surface areas of two spheres are in the ratio of 4 : 25, then find the ratio of their volumes.

Options :

1. 5 : 2

2. 125 : 8
3. 8 : 125
4. 4 : 25
5.

Answer : 8 : 125

- Question No. 72

A can complete 25% of the work in 4 days, B can complete 50% of the same work in 12 days and C can complete the same work in 32 days. They staned working together but C left after 4 days of the start and A left 6 days before the completion of the work. In how many days was the work completed?

Options :

1. 10 days
2. 12 days
3. 8 days
4. 14 days
5.

Answer : 12 days

- Question No. 73

A number is three times another number and their HCF is 8. What is the sum of the squares of the numbers?

Options :

1. 640
2. 512
3. 1024
4. 1000
5. none of these

Answer : 640

- Question No. 74

The sum of three numbers is 118. If the ratio of the first number to the second number is 3 : 4 and that of the second number to the third number is 5 : 6. Find the third number.

Options :

1. 30
2. 58
3. 48
4. 40
5.

Answer : 48

- Question No. 75

An anicle was sold for ₹1,215 after giving a discount of 19%. If a discount of 17.5% is given, then for how much (in ₹) should the article be sold?

Options :

1. 1,527.30
2. 1,327.50
3. 1,237.50
4. 1,723.50
5.

Answer : 1,237.50

- Question No. 76

The following sentence has been split into four segments. Identify the segment that contains a grammatical error.

Did you forgot / to post / the letter / that I gave you?

Options :

ixamBee Prepare 50% Faster

1. the letter
2. to post
3. Did you forgot
4. that I gave you
5.

Answer : Did you forgot

- Question No. 77

Select the INCORRECTLY spelt word.

Options :

1. Glich
2. Glove
3. Glade
4. Gleam
5.

Answer : Glich

ixamBee Prepare 50% Faster

- Question No. 78

Select the INCORRECTLY spelt word.

Options :

1. Guarantee
2. Discipline
3. Appreciate
4. Guidence
5.

Answer : Guidence

ixamBee Prepare 50% Faster

- Question No. 79

Select the most appropriate option that can substitute the bold segment in the given sentence. If there is no need to substitute it, select 'No substitution required'.

There are still some sugar in the bowl.

Options :

1. is still some sugar
2. are still little sugar
3. No substitution required
4. is still few sugar
5.

Answer : is still some sugar

- Question No. 80

Select the option that can be used as a one-word substitute for the given group of words.

A collection of sticks

Options :

1. Bundle
2. Bevy
3. Brood
4. Bale
5.

Answer : Bundle

- Question No. 81

Select the most appropriate option to fill in the blank.

It is believed that physical exercise is _____ for creating a balance between the body and the mind.

Options :

1. Essential
2. Forceful
3. Demanding
4. Increased
5.

Answer : Essential

- Question No. 82

Select the most appropriate ANTONYM of the given word.

Gallant

Options :

1. Courageous
2. Cowardly
3. Heroic
4. Valiant
5.

Answer : Cowardly

- Question No. 83

Select the most appropriate option that can substitute the bold segment in the given sentence. If there is no need to substitute it, select 'No substitution required'.

Fred and Andrew were training for the Asian games.

Options :

1. is training for

2. is being training for
3. No substitution required
4. were being training for
5.

Answer : No substitution required

- Question No. 84

Select the most appropriate SYNONYM of the given word.

Disrupt

Options :

1. Disturb
2. Disgrace
3. Disagree
4. Discuss
5.

Answer : Disturb

- Question No. 85

Select the most appropriate option to fill in the blank.

The novel presents a theme of betrayal in a _____ manner.

Options :

1. Harmful
2. Tableful
3. Fruitful
4. Skilful
5.

Answer : Skilful

ixamBee Prepare 50% Faster

- Question No. 86

Select the most appropriate option that can substitute the bold segment in the given sentence. If there is no need to substitute it, select 'No substitution required'.

It didn't dawn on me until much later that he doesn't like me.

Options :

1. till late
2. until late
3. until much after
4. No substitution required
5.

Answer : No substitution required

- Question No. 87

Select the most appropriate meaning of the given idiom.

A cold fish

Options :

1. An unemotional person
2. A nervous person
3. A boring person
4. A sensitive person
5.

Answer : An unemotional person

- Question No. 88

Select the option that can be used as a one-word substitute for the given group of words.

A system of government in which most of the important decisions are taken by state officials rather than by elected representatives.

Options :

1. Aristocracy
2. Monarchy
3. Democracy
4. Bureaucracy
5.

Answer : Bureaucracy

- Question No. 89

Parts of the given sentence have been given as options. One of them contains a grammatical error. Select the option that has the error.

India has produce many well-known scientists who have received accolades all over the world.

Options :

1. who have received
2. India has produce
3. well-known scientists
4. all over the world
5.

Answer : India has produce

- Question No. 90

Select the most appropriate synonym of the given word.

Coarse

Options :

1. Happy
2. Kind
3. Polite
4. Crude
5.

Answer : Crude

- Question No. 91

Select the option that can be used as a one-word substitute for the given group of words.

A building where monks live as a community

Options :

1. Monastery
2. Villa
3. Cottage
4. Condo
5.

Answer : Monastery

- Question No. 92

Select the most appropriate meaning of the given idiom.

Vanish into thin air

Options :

1. Dilute entirely
2. Disappear completely
3. Postpone finally
4. Mix permanently
5.

Answer : Disappear completely

- Question No. 93

Select the most appropriate ANTONYM of the given word.

Hearty

Options :

1. Aloof
2. Cordial
3. Warm
4. Robust
5.

Answer : Aloof

- Question No. 94

Select the most appropriate option to fill in the blank.

_____ of money prevented me from purchasing the house.

Options :

1. Short
2. Less
3. Limit
4. Lack
5.

Answer : Lack

- Question No. 95

The following sentence has been divided into parts. One of them may contain an error. Select the part that contains the error from the given options. If you don't find any error, select 'No error' as your answer.

I wants / to borrow your bicycle / for a day.

Options :

1. for a day
2. to borrow your bicycle
3. No error
4. I wants
5.

Answer : I wants

Direction:
In the following passage, some words have been deleted. Read the passage carefully and select the most appropriate option to fill in each blank.

Jog Falls is one of the highest waterfalls in India. It is made by Sharavati river (1)_____ through the Western Ghats. It is surrounded (2)_____ a beautiful tropical forest. During summer, there is not (3)_____ water in the river but during monsoons, (4)_____ river is swollen with water and the Falls create a (5)_____ spectacle.

- Question No. 96

Select the most appropriate option to fill in blank no.1.

Options :

1. Flowed
2. Flow
3. Flowing
4. Flows
5.

Answer : Flowing

Direction:

ixamBee Prepare 50% Faster

In the following passage, some words have been deleted. Read the passage carefully and select the most appropriate option to fill in each blank.

Jog Falls is one of the highest waterfalls in India. It is made by Sharavati river (1)_____ through the Western Ghats. It is surrounded (2)_____ a beautiful tropical forest. During summer, there is not (3)_____ water in the river but during monsoons, (4)_____ river is swollen with water and the Falls create a (5)_____ spectacle.

- Question No. 97

Select the most appropriate option to fill in blank no.2.

Options :

1. From
2. By
3. With
4. Through
5.

Answer : From

Direction:

In the following passage, some words have been deleted. Read the passage carefully and select the most appropriate option to fill in each blank.

Jog Falls is one of the highest waterfalls in India. It is made by Sharavati river (1)_____ through the Western Ghats. It is surrounded (2)_____ a beautiful tropical forest. During summer, there is not (3)_____ water in the river but during monsoons, (4)_____ river is swollen with water and the Falls create a (5)_____ spectacle.

- Question No. 98

Select the most appropriate option to fill in blank no.3.

Options :

1. Many
2. Most

ixamBee Prepare 50% Faster

3. More
4. Much
5.

Answer : Much

Direction:

In the following passage, some words have been deleted. Read the passage carefully and select the most appropriate option to fill in each blank.

Jog Falls is one of the highest waterfalls in India. It is made by Sharavati river (1)_____ through the Western Ghats. It is surrounded (2)_____ a beautiful tropical forest. During summer, there is not (3)_____ water in the river but during monsoons, (4)_____ river is swollen with water and the Falls create a (5)_____ spectacle.

- Question No. 99

Select the most appropriate option to fill in blank no.4.

Options :

1. One
2. The
3. An
4. A
5.

Answer : The

Direction:

In the following passage, some words have been deleted. Read the passage carefully and select the most appropriate option to fill in each blank.

Jog Falls is one of the highest waterfalls in India. It is made by Sharavati river (1)_____ through the Western Ghats. It is surrounded (2)_____ a beautiful tropical forest. During summer, there is not (3)_____ water in the river but during monsoons, (4)_____ river is swollen with water and the Falls create a (5)_____ spectacle.

- Question No. 100

Select the most appropriate option to fill in blank no.5.

Options :

1. Different
2. Peculiar
3. Amazing
4. Fantastic
5.

Answer : Amazing

Attempt Mock Test Now

All ixamBee Mock Test are FREE @ www.ixamBee.com